**1.**

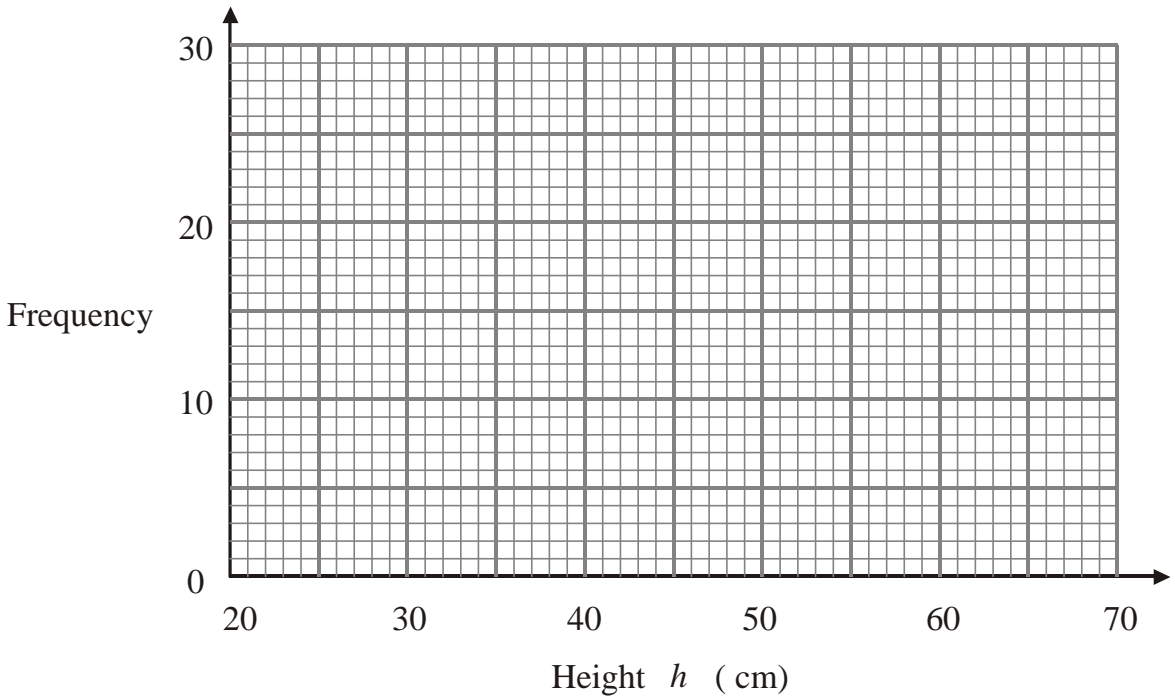

The table shows some information about the heights ($h$ *cm*) of 60 plants.

| **Height ($h$ cm)** | **Frequency** |
|---|---|
| $20 < w \leq 30$ | 8 |
| $30 < w \leq 40$ | 13 |
| $40 < w \leq 50$ | 25 |
| $50 < w \leq 60$ | 10 |
| $60 < w \leq 70$ | 4 |

Draw a frequency polygon to show this information.

**(4 marks)**

**2.**

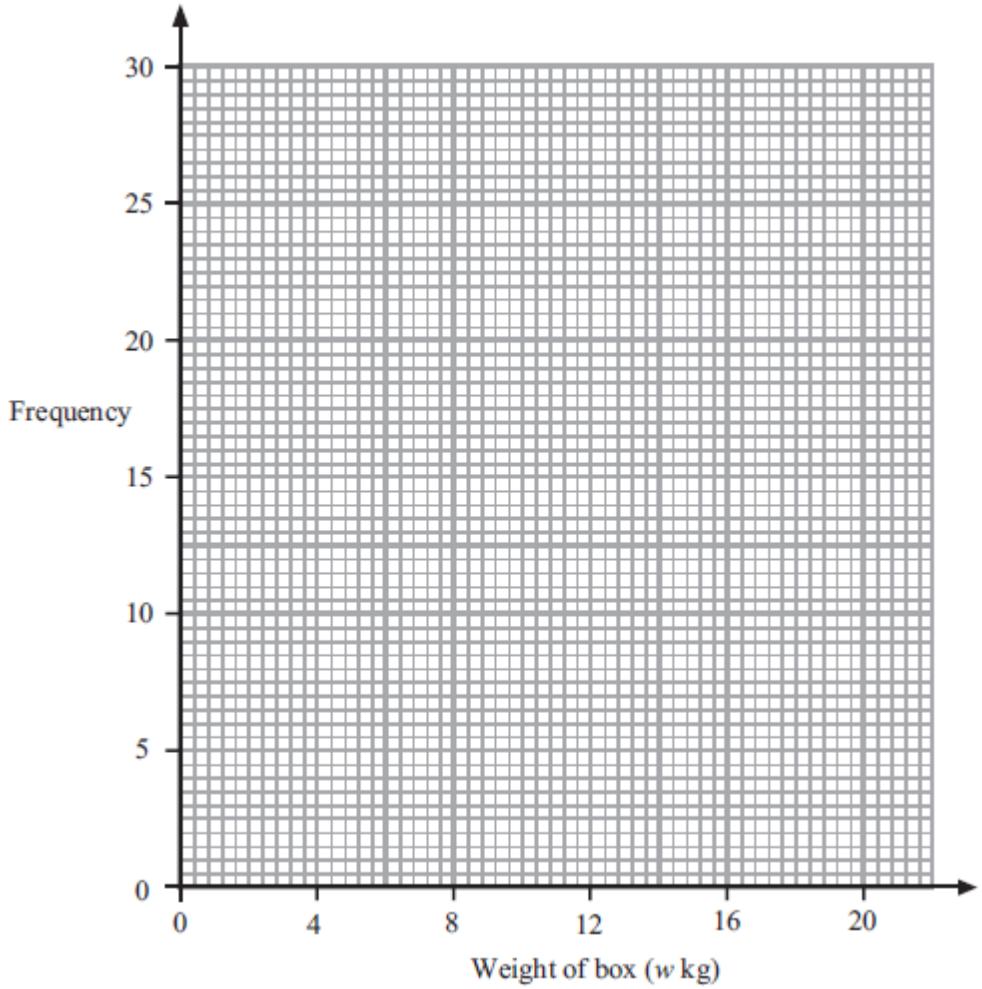

The table shows some information about the weights, in kg, of 100 boxes.

| **Weight of box ($w$ kg)** | **Frequency** |
|---|---|
| $0 < w \leq 4$ | 10 |
| $4 < w \leq 8$ | 17 |
| $8 < w \leq 12$ | 28 |
| $12 < w \leq 16$ | 25 |
| $16 < w \leq 20$ | 20 |

Draw a frequency polygon to show this information.

**(4 marks)**

**3.**

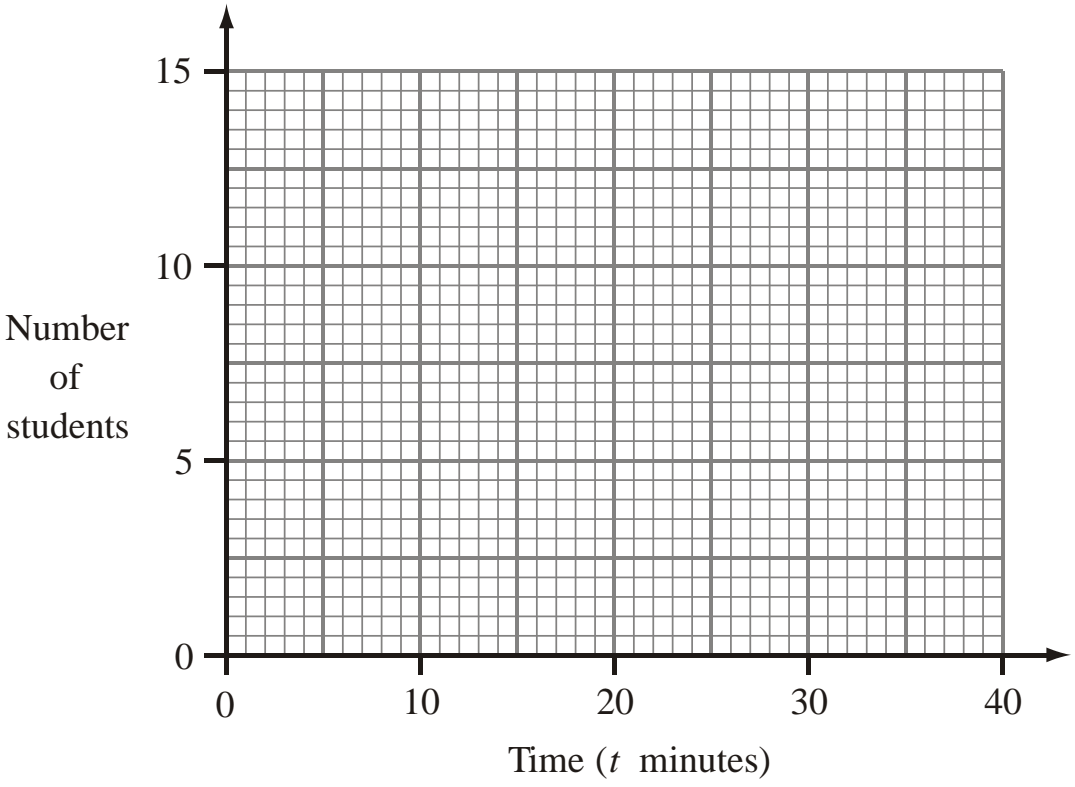

30 students ran a cross-country race.
Each student's time was recorded.

The table shows information about these times.

| Time ($t$ minutes) | Frequency |
|---|---|
| $10 \leq t < 14$ | 2 |
| $14 \leq t < 18$ | 5 |
| $18 \leq t < 22$ | 12 |
| $22 \leq t < 26$ | 8 |
| $26 \leq t < 30$ | 3 |

On the grid, draw a frequency polygon to show this information.

**(4 marks)**

**4.**

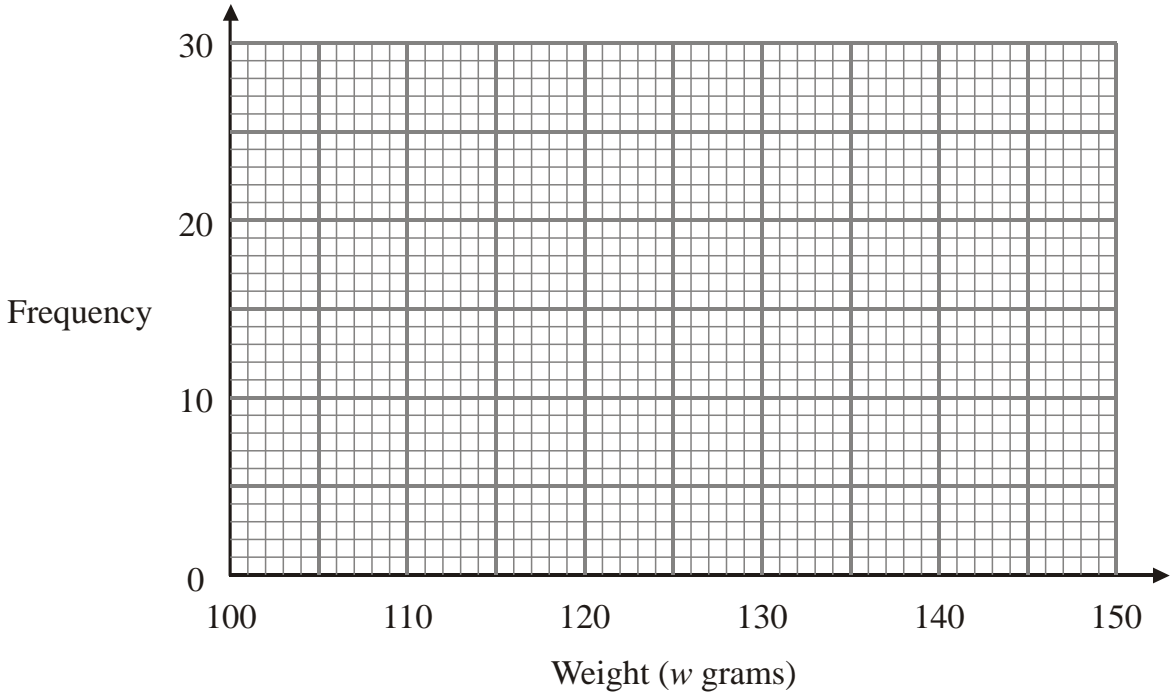

The table shows some information about the weights ($w$ grams) of 60 apples.

| **Weight ($w$ grams)** | **Frequency** |
|---|---|
| $100 \leq w < 110$ | 5 |
| $110 \leq w < 120$ | 9 |
| $120 \leq w < 130$ | 14 |
| $130 \leq w < 140$ | 24 |
| $140 \leq w < 150$ | 8 |

Draw a frequency polygon to show this information.

**(4 marks)**

**5.** The frequency table gives information about the times it took some office workers to get to the office one day.

| Time ($t$ minutes) | Frequency |
|---|---|
| $0 < t \leq 10$ | 4 |
| $10 < t \leq 20$ | 8 |
| $20 < t \leq 30$ | 14 |
| $30 < t \leq 40$ | 16 |
| $40 < t \leq 50$ | 6 |
| $50 < t \leq 60$ | 2 |

(a)

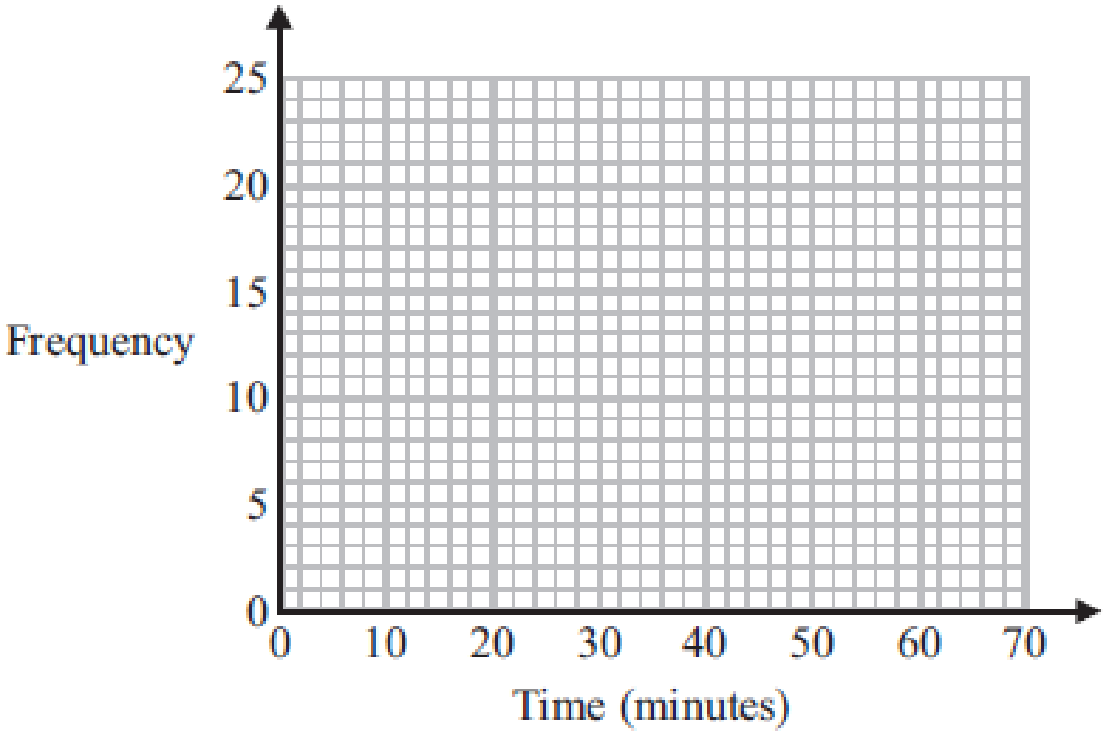

Draw a frequency polygon for this information.

**(3)**

(b) Write down the modal class interval.

.....

**(1)**

One of the office workers is chosen at random.

(c) Work out the probability that this office worker took more than 40 minutes to get to the office.

.....

**(2)**

**(6 marks)**

**6.** The table gives information about the lengths of the branches on a bush.

| **Length($L$cm)** | **Frequency** |
|---|---|
| $0 \le L < 10$ | 20 |
| $10 \le L < 20$ | 12 |
| $20 \le L < 30$ | 10 |
| $30 \le L < 40$ | 8 |
| $40 \le L < 50$ | 6 |
| $50 \le L < 60$ | 0 |

(a)

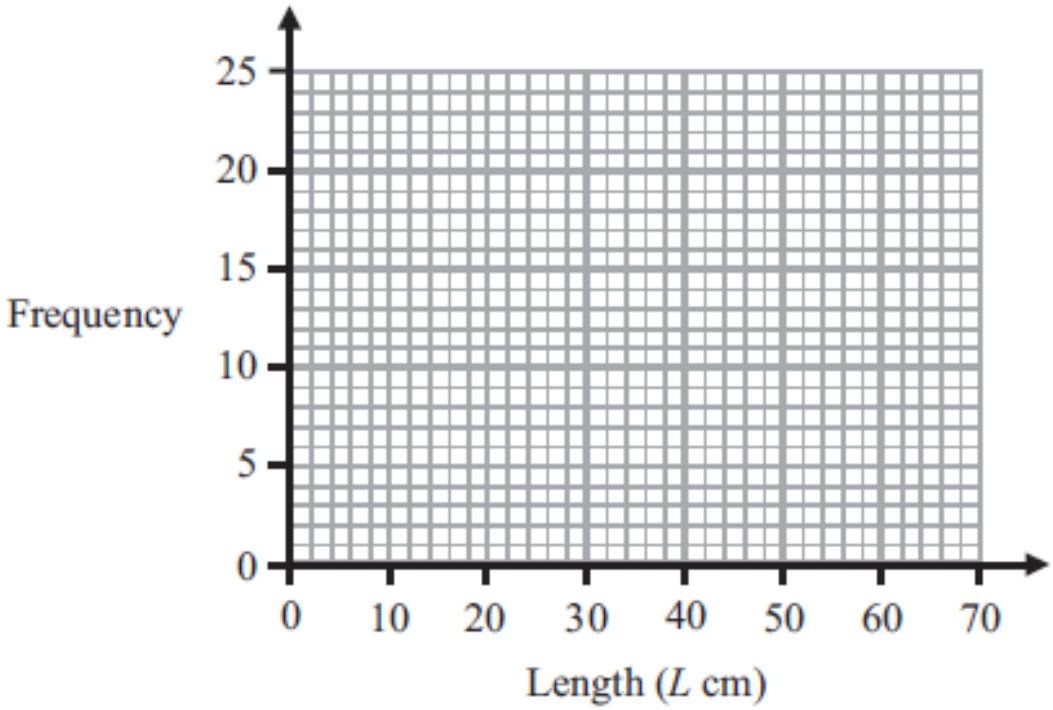

Draw a frequency polygon to show this information.

**(3)**

(b) Write down the modal class interval.

.....

**(1)**

One of the branches is chosen at random.

(c) Work out the probability that this branch less than 20 cm long.

.....

**(2)**

**(6 marks)**

**7.** In one month, Janet travelled by bus 25 times and by train 25 times.
The grouped frequency table records the number of minutes ($x$ minutes) late each of her buses and trains were.

| Minutes late | Bus | Train |
|---|---|---|
| $0 \le x < 5$ | 5 | 9 |
| $5 \le x < 10$ | 15 | 6 |
| $10 \le x < 15$ | 4 | 6 |
| $15 \le x < 20$ | 1 | 2 |
| $20 \le x < 25$ | 0 | 3 |

(a)

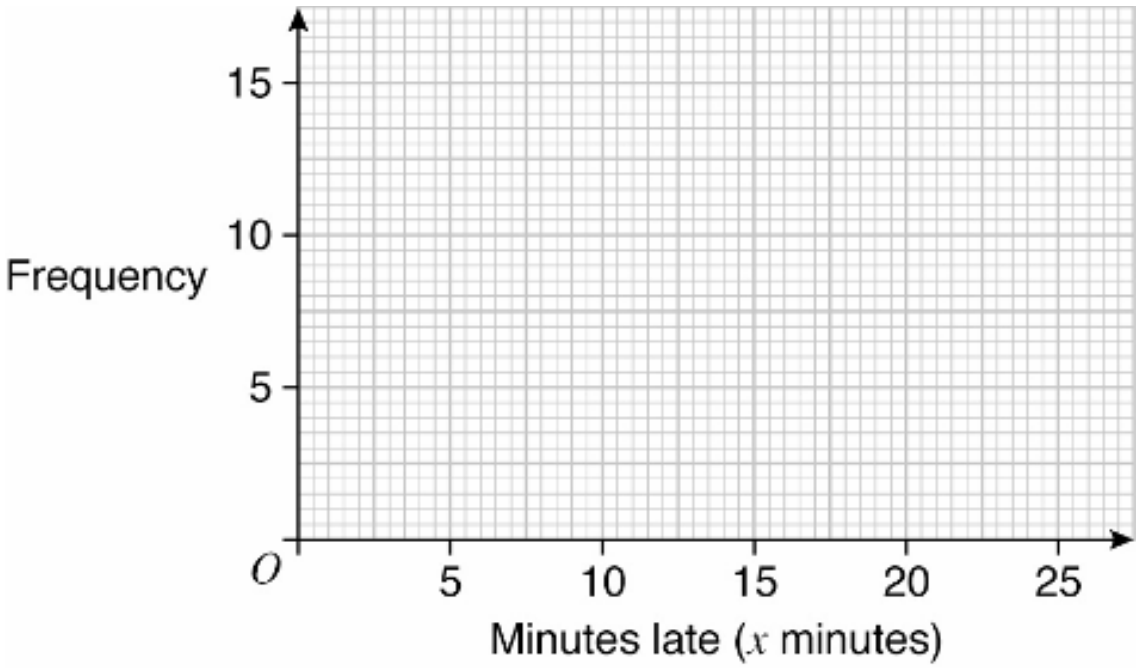

On the grid below draw two frequency polygons to illustrate this data.

**(3)**

(b) Use your polygons to compare the lateness of buses and trains and comment on any differences you observe.

.....

.....

.....

**(2)**
**(5 marks)**