Exam Papers Practice

8.1 Human Population Dynamics

Question Paper

Course	SL IB Environmental Systems & Societies (ESS)
Section	8. Human Systems & Resource Use
Topic	8.1 Human Population Dynamics
Difficulty	Medium

Exam Papers Practice

To be used by all students preparing for
SL IB Environmental Systems & Societies (ESS)
Students of other boards may also find this useful

Question 1a

Suggest **three** issues resulting from human population increase.

[3 marks]

Exam Papers Practice

Question 1b

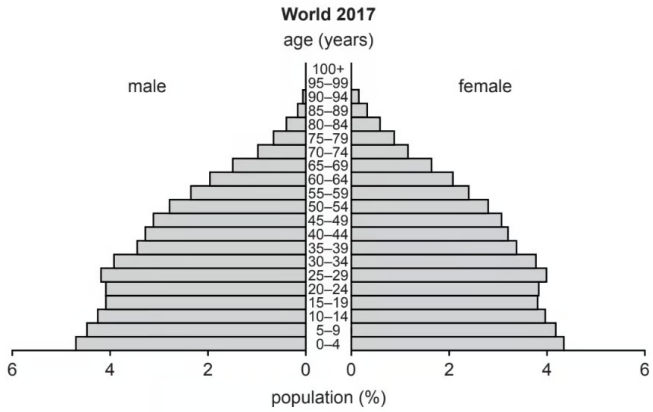

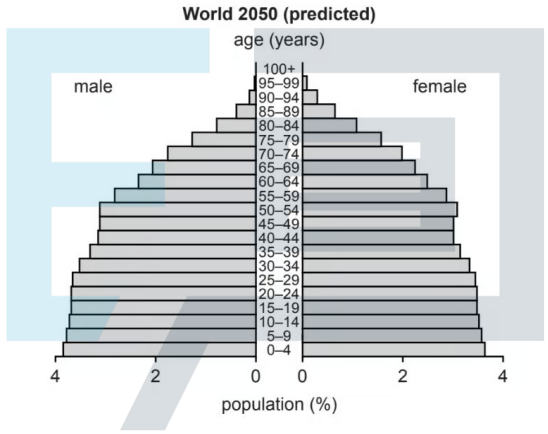

The figures below show the population of the world in 2017 and one prediction of the world population in 2050.

i)

What was the percentage of females aged 25–29 in the world in 2017?

[1]

ii)

Describe the predicted percentage changes in the world population in people aged from 0 to 49 and those aged 50 and over.

[2]

[3 marks]

Exam Papers Practice

Question 2

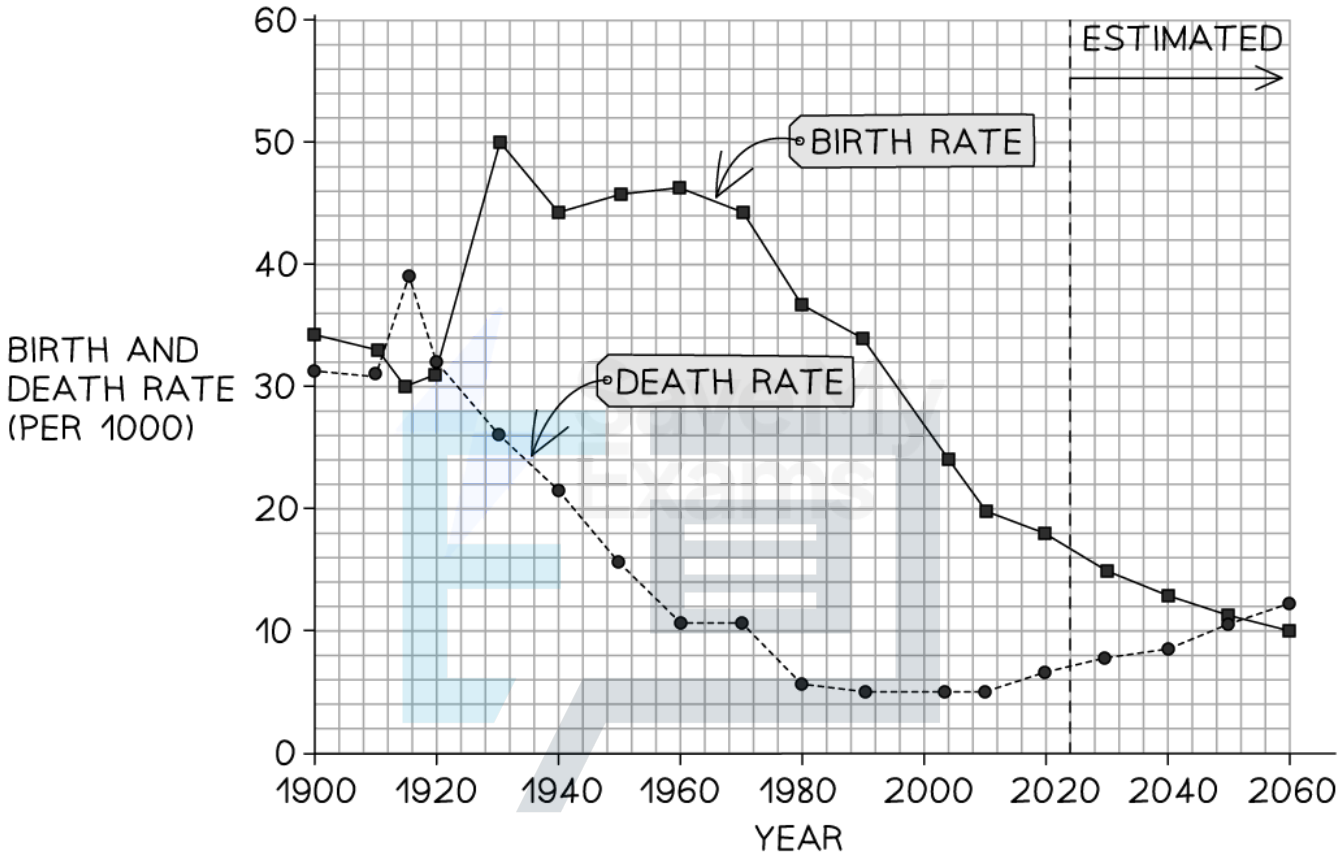

The figure below shows information about birth rates and death rates in Mexico (an LEDC) between 1900 and 2060 (estimated from 2024 onwards).

Copyright © Save My Exams. All Rights Reserved
Exam Papers Practice

Suggest reasons to explain why the population growth rate in Mexico is predicted to decrease between the present day and 2060.

[4 marks]

Question 3

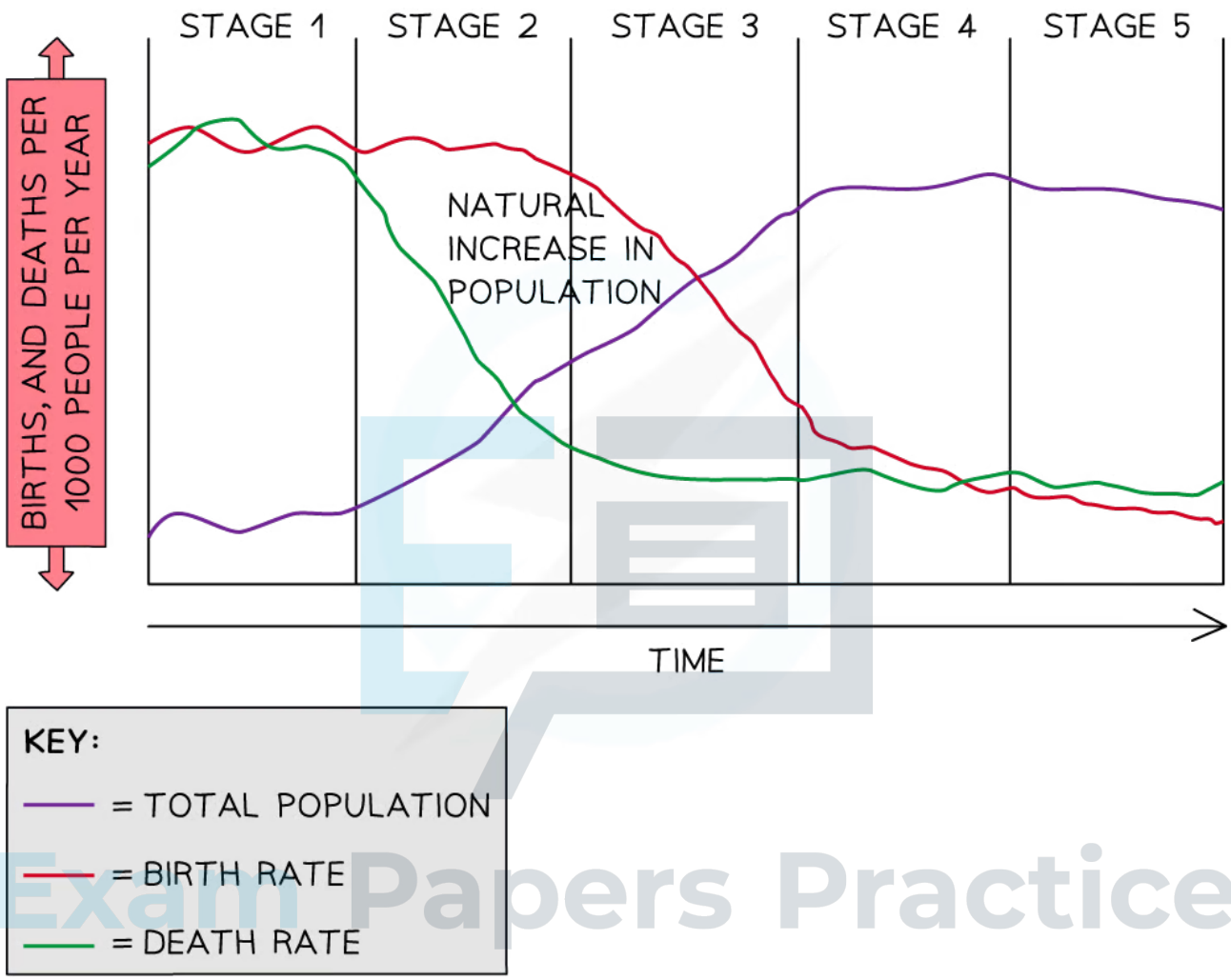

The figure below shows a simple version of the Demographic Transition Model.

Copyright © Save My Exams. All Rights Reserved

Using information from the figure, explain why the rate of population growth changes as a country moves from Stage 1 to Stage 4.

[4 marks]

Question 4

Outline why birth rates are still high in many LEDCs.

[4 marks]

Exam Papers Practice