**1.**

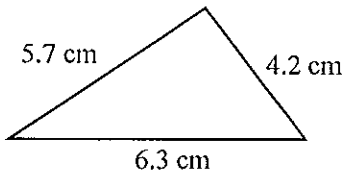

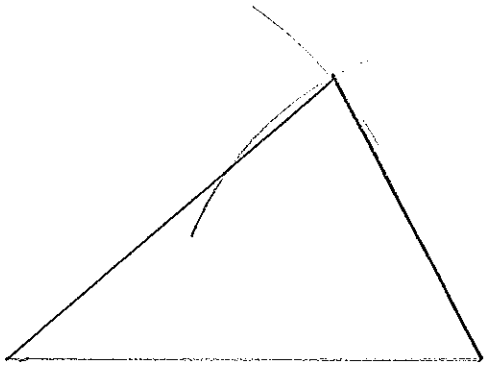

Here is a sketch of a triangle.

In the space below, use ruler and compasses to **construct** this triangle accurately. You must show all construction lines.

**(3 marks)**

**2.**

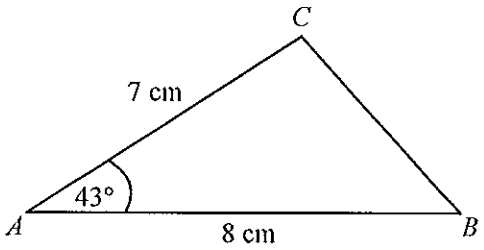

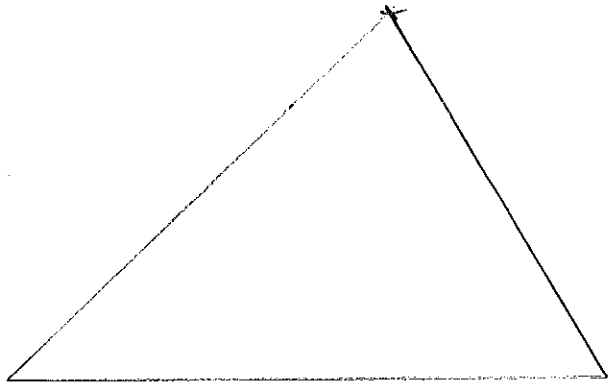

Diagram **NOT** accurately drawn

*ABC* is a triangle.
*AB* = 8 cm.
*AC* = 1 cm.
Angle *A* = 43°.

In the space below, make an accurate drawing of triangle *ABC*.

**(3 marks)**

**3.**

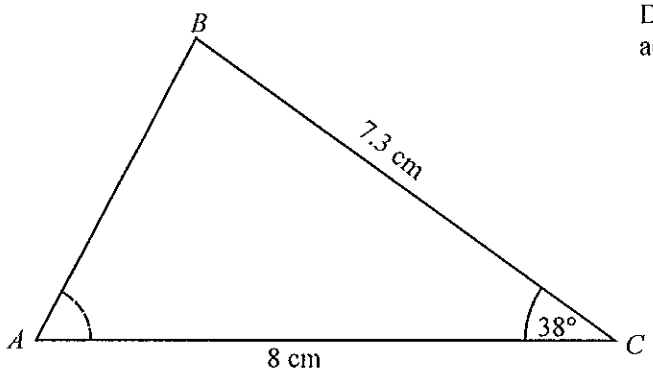

Diagram **NOT** accurately drawn

The diagram shows a sketch of triangle *ABC*.

$BC = 7.3$ cm.
$AC = 8$ cm.
Angle $C = 38°$.

(a)

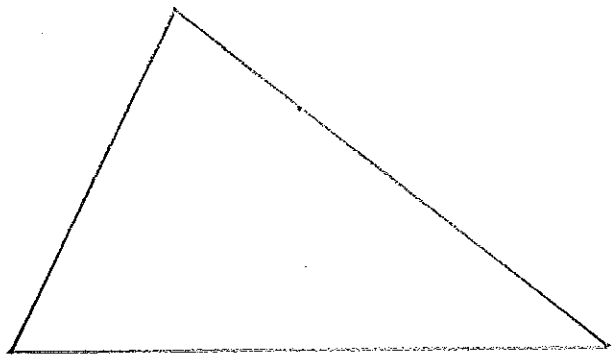

Make an accurate drawing of triangle *ABC*.

**(3)**

(b) Measure the size of angle *A* on your diagram.

63 °

**(1)**

(63.4)

**(4 marks)**

**4.**

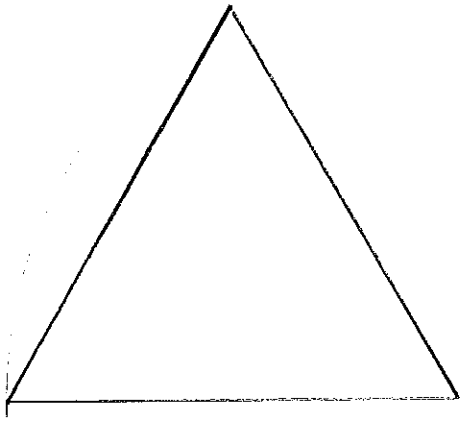

In the space below, use ruler and compasses to **construct** an equilateral triangle with sides of length 6 centimetres.
You must show all your construction lines.

**(3 marks)**

**5.**

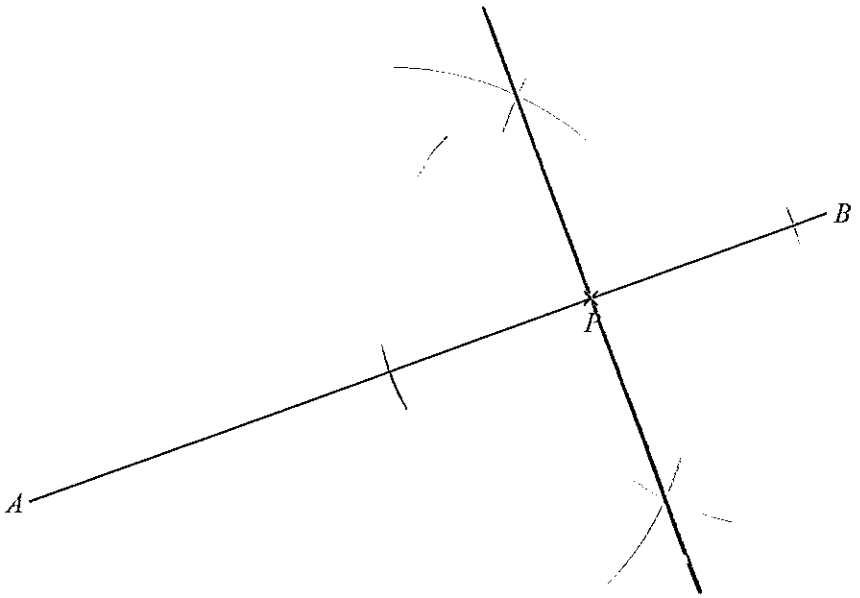

Use the ruler and compasses to **construct** the perpendicular to the line segment $AB$ that passes through the point $P$.
You must show all construction lines.

**(3 marks)**

**6.**

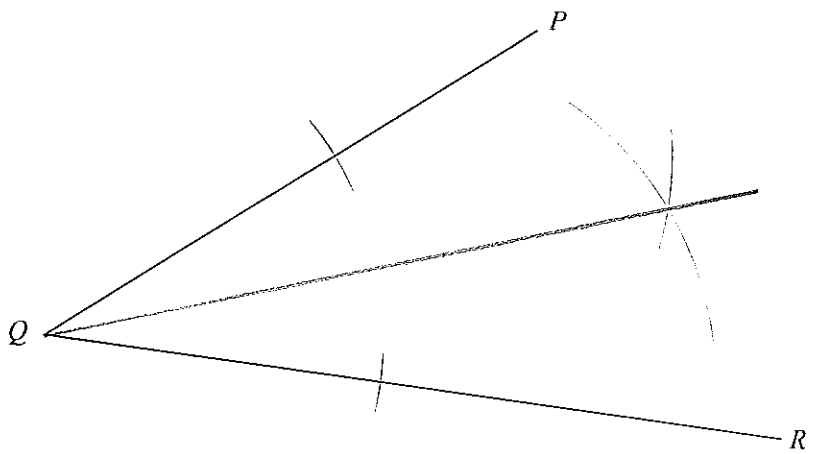


Use ruler and compasses to **construct** the bisector of angle $PQR$.
You must show all your construction lines.

**(3 marks)**

**7.**

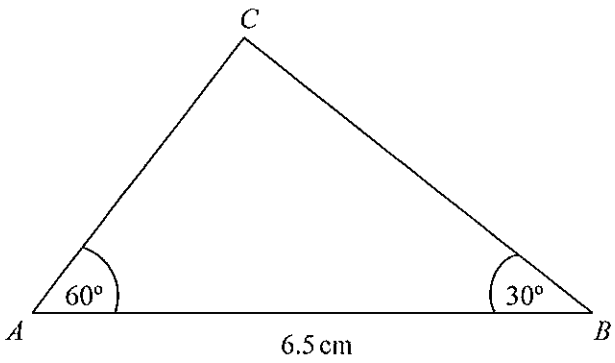


Diagram **NOT** accurately drawn

(a)

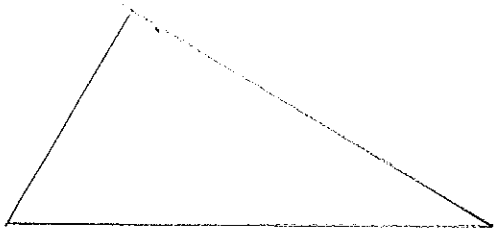

Make an accurate drawing of triangle *ABC*.

**(3)**

(b) Measure the size of the angle at *C* in your triangle.

.....90.....°

**(1)**

**(4 marks)**

**8.**

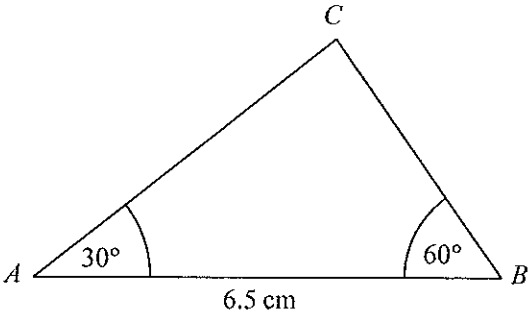


Diagram **NOT** accurately drawn

(a)

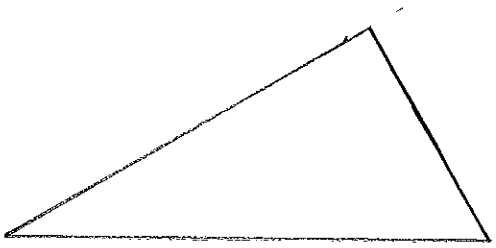

Make an accurate drawing of this triangle.

**(2)**

(b) Measure the length of the line *AC* on your drawing.
You must state the units.

5.6cm

**(2)**

The size of the angle in the triangle at *C* is 90°.

(c) Write down the mathematical name for this type of angle.

right angled

**(1)**

**(5 marks)**

**9.**

Diagram **NOT** accurately drawn

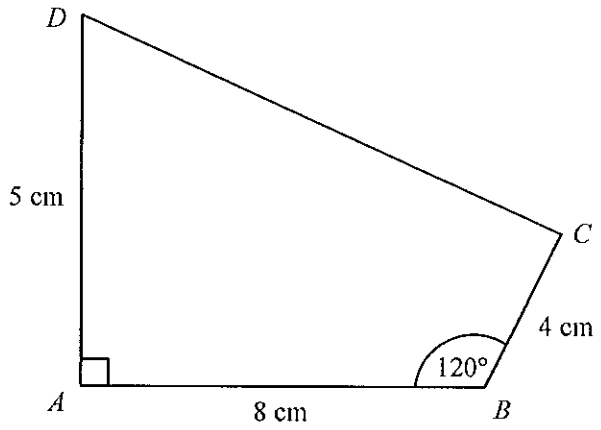


Make an accurate drawing of the quadrilateral *ABCD* in the space below.

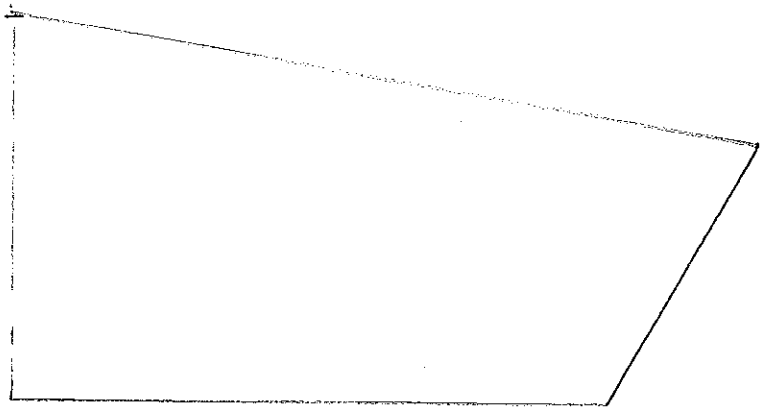

**(4 marks)**

**10.**

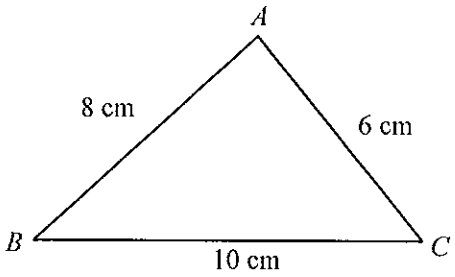

Diagram **NOT** accurately drawn

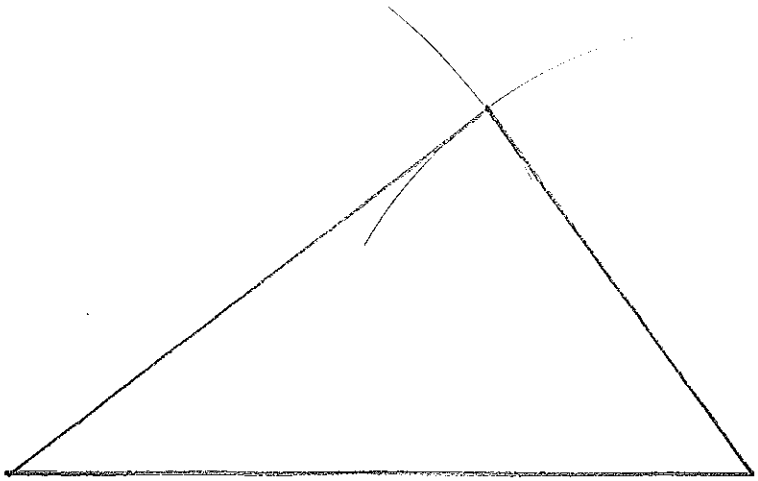

*ABC* is a triangle.
*AB* = 8 cm.
*AC* = 6 cm.
*BC* = 10 cm.

Use ruler and compasses to construct an accurate drawing of triangle *ABC*.

You must show all your construction lines.

**(3 marks)**

**11.**

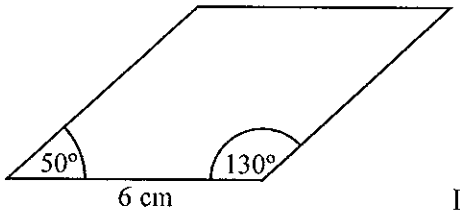

Diagram **NOT** accurately drawn

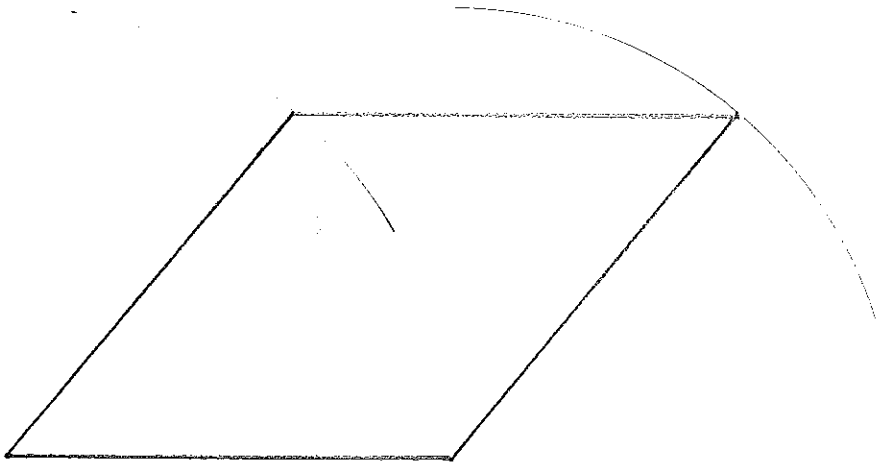

Here is a sketch of a rhombus.

The rhombus has a side of length 6 cm.
One angle of the rhombus is 50°.
Another angle of the rhombus is 130°.

Use a ruler and a protractor to make an accurate drawing of the rhombus.

**(4 marks)**