EXAM PAPERS PRACTICE

Alternating Current & Transformers

TOPIC QUESTIONS

Level	AS Level
Subject	Physics
Exam Board	AQA
Paper Type	Multiple Choice

Time Allowed : 30min

EXAM PAPERS PRACTICE

1.

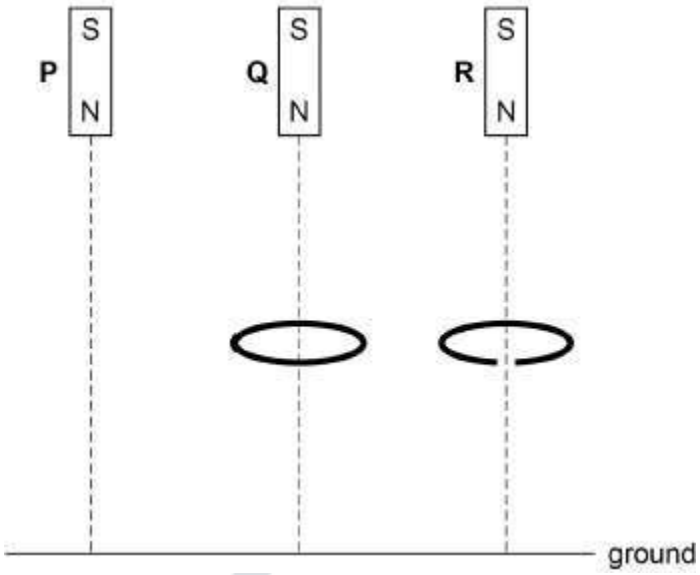

Three identical magnets **P**, **Q** and **R** are released simultaneously from rest and fall to the ground from the same height.

P falls directly to the ground.
Q falls through the centre of a thick horizontal conducting ring.
R falls through a similar ring that has a gap cut into it.

In which order do the magnets reach the ground?

EXAM PAPERS PRACTICE

A **P** and **R** arrive together, followed by **Q**.

B **P** and **Q** arrive together, followed by **R**.

C **P** arrives first, followed by **Q** which is followed by **R**.

D All three magnets arrive simultaneously.

2. A transformer has an efficiency of 80%
It has 7000 turns on its primary coil and 175 turns on its secondary coil. When the primary of the transformer is connected to a 240 V ac supply, the secondary current is 8.0 A

What are the primary current and secondary voltage?

	Primary current / mA	Secondary voltage / V
A	250	6.0
B	160	6.0
C	250	9600
D	160	9600

3.

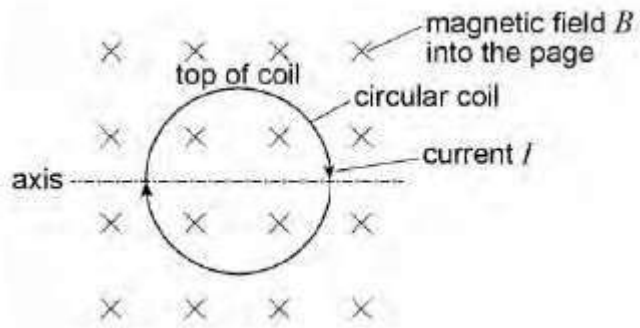

The diagram shows a clockwise current I in a circular coil placed in a uniform magnetic field B with the plane of the coil perpendicular to the magnetic field.

What is the effect on the coil of the interaction between the current and the magnetic field?

A It rotates about the axis with the top moving out of the page.

B It rotates about the axis with the top moving into the page.

C It causes an increase in the diameter of the coil.

D It causes a decrease in the diameter of the coil.

EXAM PAPERS PRACTICE

4.

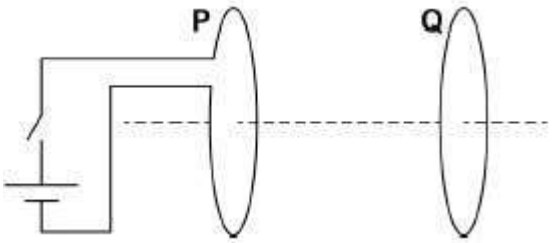

A coil **P** is connected to a cell and a switch.

A second closed coil **Q** is parallel to **P** and is arranged on the same axis.

When the switch is closed, coil **Q** experiences a force.

Which row describes the force on **Q**?

	Force	**Direction of force**
A	increases to constant value	to left
B	increases to constant value	to right
C	increases then decreases	to left
D	increases then decreases	to right

5.

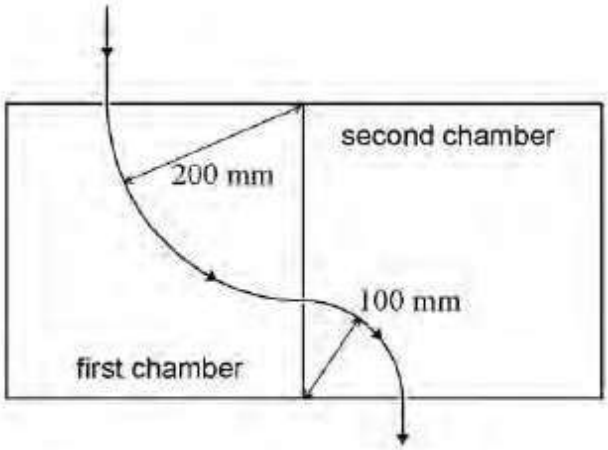

Different magnetic fields are present in the two chambers shown. A particle enters the first chamber at a velocity of 80 m s^{-1} and is deflected into a circular path of radius 200 mm
In the second chamber it follows a circular path of radius 100 mm

The particle leaves the second chamber at a speed of

A 20 m s^{-1} **B** 40 m s^{-1} **C** 80 m s^{-1} **D** 160 m s^{-1}

6. An electron moves due North in a horizontal plane with uniform speed. It enters a uniform magnetic field directed due South in the same plane. Which one of the following statementsconcerning the motion of the electron in the magnetic field is correct?

A It continues to move North with its original speed.

B It slows down to zero speed and then accelerates due South.

C It is accelerated due West.

D It is accelerated due North.

EXAM PAPERS PRACTICE

7. Which line, **A** to **D**, gives correct units for both magnetic flux and magnetic flux density?

	magnetic flux	magnetic flux density
A	Wb m^{-2}	Wb
B	Wb	T
C	Wb m^{-2}	T m^{-2}
D	T m^{-2}	Wb m^{-2}

EXAM PAPERS PRACTICE

8.

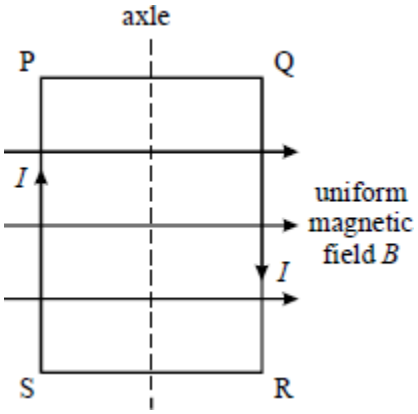

A coil, mounted on an axle, has its plane parallel to the flux lines of a uniform magnetic field B, asshown. When a current I is switched on, and before the coil is allowed to move,

A there are no forces due to B on the sides SP and QR.

B there are no forces due to B on the sides PQ and RS.

C sides SP and QR tend to attract each other.

D sides PQ and RS tend to attract each other.

EXAM PAPERS PRACTICE

9. 9.

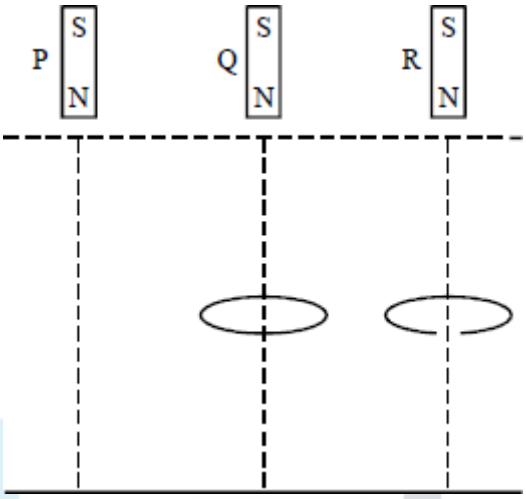

Three identical magnets P, Q and R are released simultaneously from rest and fall to the ground from the same height. P falls directly to the ground, Q falls through the centre of a thick conducting ring and R falls through a ring which is identical except for a gap cut into it. Which oneof the statements below correctly describes the sequence in which the magnets reach the ground?

EXAM PAPERS PRACTICE

A P and R arrive together followed by Q.

B P and Q arrive together followed by R.

C P arrives first, followed by Q which is followed by R.

D All three magnets arrive simultaneously.

10.

10.

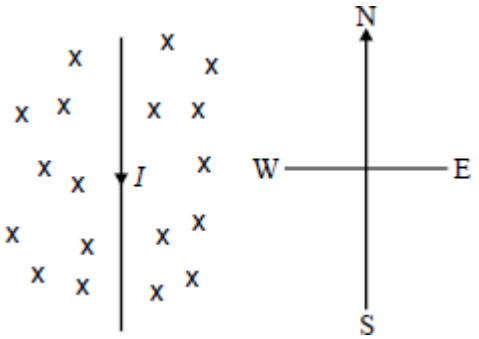

The diagram shows a wire carrying a current, *I*, in the plane of the paper and in the south direction. A magnetic field is applied perpendicularly to the paper and acts into the paper. What isthe direction of the force acting on the wire?

A north

B south

C east

EXAM PAPERS PRACTICE

D west

11.

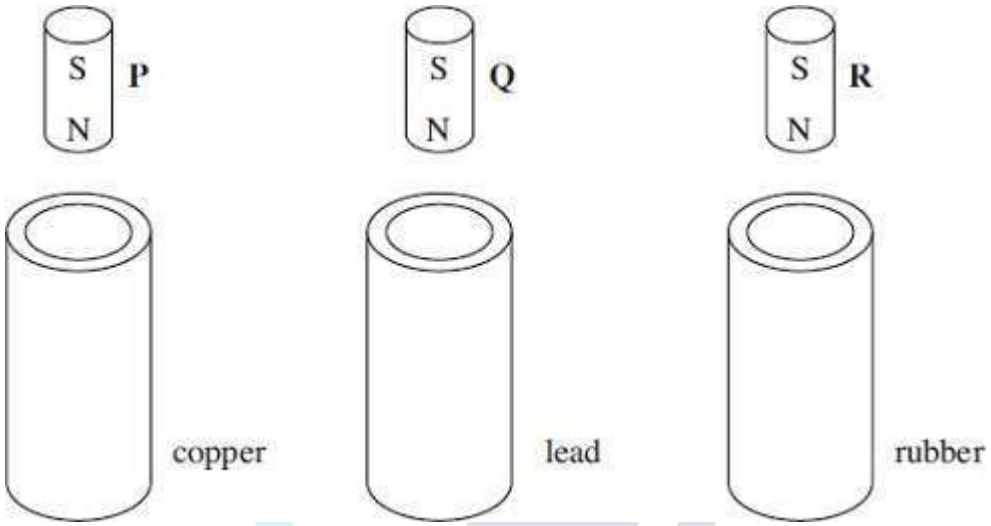

Three vertical tubes, made from copper, lead and rubber respectively, have identical dimensions. Identical, strong, cylindrical magnets P, Q and R are released simultaneously from the same distance above each tube. Because of electromagnetic effects, the magnets emerge from thebottom of the tubes at different times.

Which line, A to D, in the table shows the correct order in which they will

emerge?resistivity of copper = 1.7×10^{-8} Ωm

resistivity of lead = 22×10^{-8}

Ωmresistivity of rubber = $50 \times$

10^{13} Ωm

	emerges first	emerges second	emerges third
A	P	Q	R
B	R	P	Q
C	P	R	Q
D	R	Q	P

12.

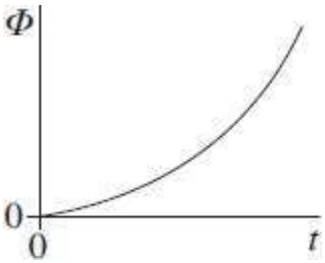

The graph shows how the magnetic flux, Φ, passing through a coil changes with time, t.

Which one of the following graphs could show how the magnitude of the emf, V, induced in thecoil varies with t?

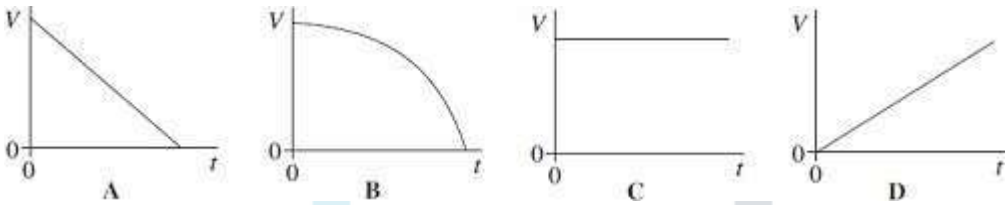

13.

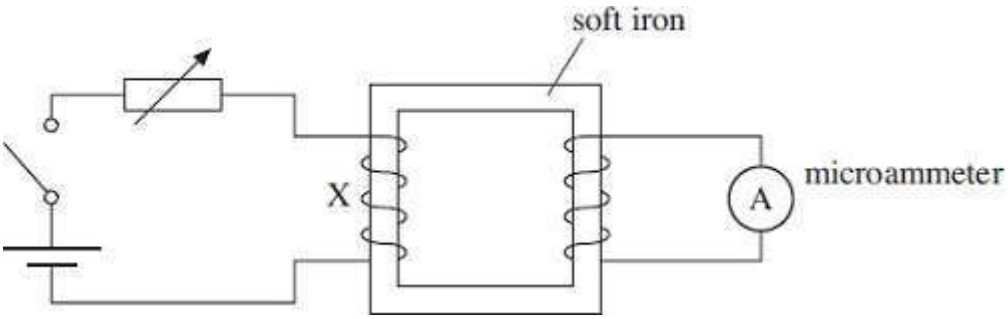

Using the circuit shown, and with the switch closed, a small current was passed through the coil X. The current was slowly increased using the variable resistor. The current reached amaximum value and was then switched off.

The maximum reading on the microammeter occurred when

A the small current flowed at the start.
B the current was being increased.
C the current was being switched off.
D the current in X was zero.

14. When a mobile phone is being recharged, the charger heats up. The efficiency of the transformer in the charger can be as low as 15% when drawing a current of 50 mA from a 230 Vmains supply. If the charging current required is 350 mA, what is the approximate output voltage at this efficiency?

A **4.9 V**
B **11 V**
C **28 V**
D **33 V**

15.

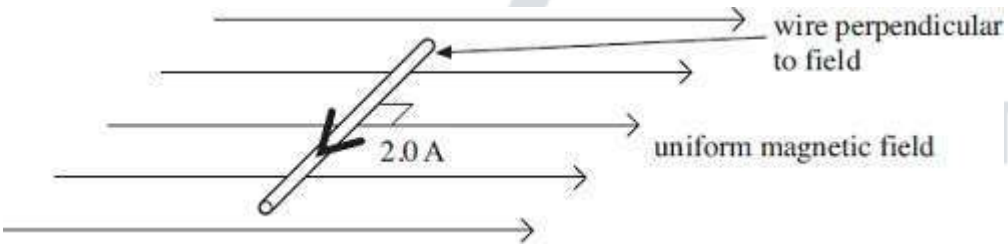

A horizontal straight wire of length 0.30 m carries a current of 2.0 A perpendicular to a horizontal uniform magnetic field of flux density 5.0×10^{-2} T. The wire 'floats' in equilibrium inthe field.

What is the mass of the

wire?

A 8.0×10^{-4} kg

B 3.1×10^{-3} kg

C 3.0×10^{-2} kg

D 8.2×10^{-1} kg

16.

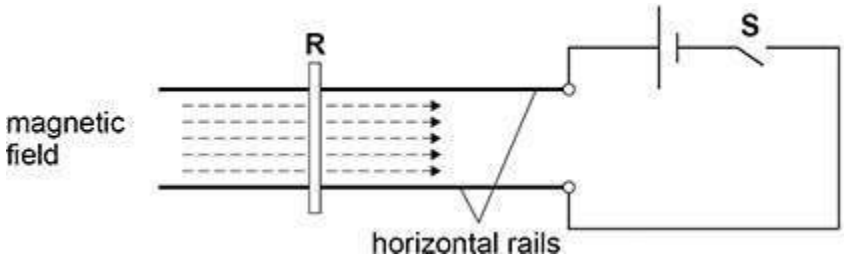

A short copper rod **R** is placed on a pair of thick horizontal parallel copper rails. A horizontal magnetic field exists in the direction shown by the dashed arrows. The diagram shows the apparatus when viewed from directly above.

When switch **S** is closed, **R** will tend to

A lift upwards away from the rails.

B move to the left.

C move to the right.

D be pressed downwards onto the rails.

EXAM PAPERS PRACTICE

17.

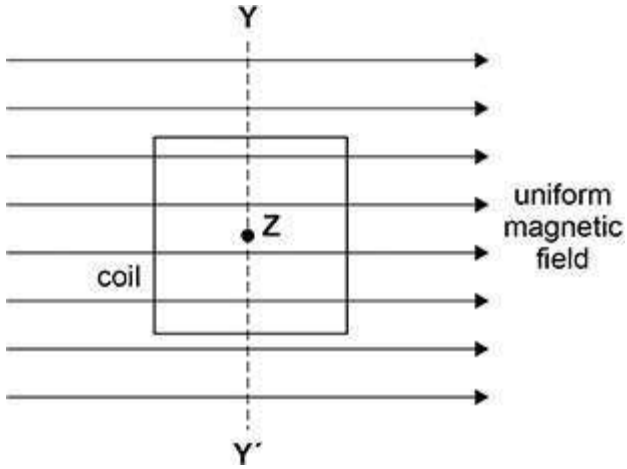

The diagram shows a square coil with its plane parallel to a uniform magnetic field.

The coil always remains within the magnetic field.
There are four possible changes to the position of the coil:

- moving it to the left
- moving it towards **Y**

- rotating it about the axis **YY´**
- rotating it about an axis **Z** that is at its centre and perpendicular to the plane of the coil.

EXAM PAPERS PRACTICE

How many of these changes will result in an induced emf in the coil while the change occurs?

A one

B two

C three

D four

18. Mains electricity is rated 230 V in the UK.Which

is correct?

A The mean voltage is 163 V.

B The peak voltage is 230 V.

C The root mean square voltage is 325 V.

D The peak-to-peak voltage is 650 V.

19. In a resistor of resistance R, a steady current I dissipates a power P.

In a resistor of resistance $\frac{R}{2}$ there is an alternating current of root mean square value $3I$.

What is the mean power dissipated in the resistor of resistance $\frac{R}{2}$?

A $9P$

B $\frac{9}{2}P$

C $\frac{9}{4}P$

D $\frac{3}{2}P$

EXAM PAPERS PRACTICE

20. The primary winding of a transformer has 200 turns and the secondary winding has 1600 turns. A root mean square (rms) alternating voltage of 25 V is applied to the primary winding causing aprimary rms current of 4.0 A. The transformer is 90% efficient.

What are the rms values of the secondary voltage and the secondary current?

	Secondary voltage / V	**Secondary current / A**
A	200	0.50
B	200	0.45
C	180	0.50
D	3.1	29.0

EXAM PAPERS PRACTICE