# DP IB Maths: AA HL

## 5.4 Further Integration

### Contents


- 5.4.1 Integrating Special Functions
- 5.4.2 Techniques of Integration
- 5.4.3 Definite Integrals
- 5.4.4 Further Applications of Integration


© 2025 Exam Papers Practice. All Rights Reserved

## 5.4.1 Integrating Special Functions

### Integrating Trig Functions

**How do I integrate sin, cos and sec^2?**

- The **antiderivatives** for **sine** and **cosine** are

$$\int \sin\ x\ \mathrm{d}x = -\cos\ x + c$$

$$\int \cos\ x\ \mathrm{d}x = \sin\ x + c$$

where $c$ is the **constant** of **integration**

- Also, from the **derivative** of $\tan x$

$$\int \sec^2\ x\ \mathrm{d}x = \tan\ x + c$$

- The **derivatives** of $\sin x$, $\cos x$ and $\tan x$ are in the **formula booklet**
  - so these **antiderivatives** can be easily deduced
- For the **linear** function $ax + b$, where $a$ and $b$ are constants,

$$\int \sin\ (ax + b)\ \mathrm{d}x = -\frac{1}{a}\cos\ (ax + b) + c$$

$$\int \cos\ (ax + b)\ \mathrm{d}x = \frac{1}{a}\sin\ (ax + b) + c$$

$$\int \sec^2\ (ax + b)\ \mathrm{d}x = \frac{1}{a}\tan(ax + b) + c$$

- For **calculus** with **trigonometric** functions **angles must** be **measured** in **radians**
  - Ensure you know how to change the angle mode on your GDC

## Worked example

a) Find, in the form $F(x) + c$, an expression for each integral

i. $\int \cos x \, dx$

ii. $\int \sec^2\left(3x - \frac{\pi}{3}\right) dx$

i. $\boxed{\int \cos x \, dx = \sin x + c}$

ii. $\boxed{\int \sec^2\left(3x - \frac{\pi}{3}\right) dx = \frac{1}{3}\tan\left(3x - \frac{\pi}{3}\right) + c}$

(Linear function $ax+b$)

b) A curve has equation $y = \int 2\sin\left(2x + \frac{\pi}{6}\right) dx$. The curve passes through the point with coordinates $\left(\frac{\pi}{3}, \sqrt{3}\right)$.

Find an expression for $y$.

© 2025 Exam Papers Practice. All Rights Reserved

$$y = 2\int \sin\left(2x + \frac{\pi}{6}\right) dx$$

$$y = 2\left[-\frac{1}{2}\cos\left(2x + \frac{\pi}{6}\right)\right] + c$$

At $x = \frac{\pi}{3}$, $y = \sqrt{3}$, $\sqrt{3} = -\cos\left(\frac{2\pi}{3} + \frac{\pi}{6}\right) + c$

$$c = \cos\left(\frac{5\pi}{6}\right) + \sqrt{3}$$

$$c = \frac{\sqrt{3}}{2}$$

$$\boxed{\therefore\ y = \frac{\sqrt{3}}{2} - \cos\left(2x + \frac{\pi}{6}\right)}$$

© 2025 Exam Papers Practice. All Rights Reserved

## Integrating e^x & 1/x

### How do I integrate exponentials and 1/x?

- The **antiderivatives** involving $e^x$ and $\ln x$ are

$$\int e^x \, dx = e^x + c$$

$$\int \frac{1}{x} \, dx = \ln|x| + c$$

where $c$ is the **constant** of **integration**

  - These are given in the **formula booklet**
- For the **linear** function $(ax + b)$, where $a$ and $b$ are constants,

$$\int e^{ax+b} \, dx = \frac{1}{a} e^{ax+b} + c$$

$$\int \frac{1}{ax+b} \, dx = \frac{1}{a} \ln|ax+b| + c$$

- It follows from the last result that

$$\int \frac{a}{ax+b} \, dx = \ln|ax+b| + c$$

  - which can be deduced using **Reverse Chain Rule**
- With **ln,** it can be useful to write the constant of integration, $c$, as a logarithm
  - using the laws of logarithms, the answer can be written as a single term
  - $\int \frac{1}{x} \, dx = \ln|x| + \ln k = \ln k|x|$ where $k$ is a constant
  - This is similar to the special case of **differentiating** $\ln(ax + b)$ when $b = 0$

© 2025 Exam Papers Practice. All Rights Reserved

## Worked example

A curve has the gradient function $f'(x) = \dfrac{3}{3x+2} + e^{4-x}$.

Given the exact value of $f(1)$ is $\ln 10 - e^3$ find an expression for $f(x)$.

$$f(x) = \int \left( \frac{3}{3x+2} + e^{4-x} \right) dx$$

$$f(x) = 3\int \frac{1}{3x+2}\, dx + \int e^{4-x}\, dx$$

$$= 3\left[ \frac{1}{3} \ln|3x+2| \right] - e^{4-x} + c$$

$f(1) = \ln 10 - e^3$, $\quad \ln|3\times 1+2| - \cancel{e^{4-1}} + c = \ln 10 - \cancel{e^3}$

$$\therefore c = \ln 10 - \ln 5$$

$$c = \ln\left(\frac{10}{5}\right) = \ln 2$$

$$\boxed{\begin{aligned} \therefore f(x) &= \ln|3x+2| - e^{4-x} + \ln 2 \\ &\left(= \ln 2|3x+2| - e^{4-x}\right) \end{aligned}}$$

© 2024 Exam Papers Practice. All Rights Reserved

## 5.4.2 Techniques of Integration

### Integrating Composite Functions (ax+b)

#### What is a composite function?

- A **composite function** involves one function being applied after another
- A composite function may be described as a "function of a function"
- This Revision Note focuses on one of the functions being **linear** – i.e. of the form $\boldsymbol{ax + b}$

#### How do I integrate linear (*ax*+*b*) functions?

- A **linear function** (of $x$) is of the form $ax + b$
- The special cases for **trigonometric functions** and **exponential** and **logarithm functions** are
  - $\int \sin(ax+b)\,\mathrm{d}x = -\frac{1}{a}\cos(ax+b) + c$
  - $\int \cos(ax+b)\,\mathrm{d}x = \frac{1}{a}\sin(ax+b) + c$
  - $\int \mathrm{e}^{ax+b}\,\mathrm{d}x = \frac{1}{a}\mathrm{e}^{ax+b} + c$
  - $\int \frac{1}{ax+b}\,\mathrm{d}x = \frac{1}{a}\ln|ax+b| + c$
- There is one more special case
  - $\int (ax+b)^n\,\mathrm{d}x = \frac{1}{a(n+1)}(ax+b)^{n+1} + c$ where $n \in \mathbb{Q},\ n \neq -1$
- $c$, in all cases, is the **constant** of **integration**
- All the above can be deduced using **reverse chain rule**
  - However, spotting them can make solutions more efficient

© 2024 Exam Papers Practice. All Rights Reserved

## Worked example

Find the following integrals

a) $\int 3(7-2x)^{\frac{5}{3}}\,\mathrm{d}x$

$I = \int 3(7-2x)^{5/3}\,dx = 3\int (-2x+7)^{5/3}\,dx$

Using $\int (ax+b)^n\,dx = \frac{1}{a(n+1)}(ax+b)^{n+1} + c,$

$I = 3\left[\frac{1}{-2\times\frac{8}{3}}(-2x+7)^{8/3}\right] + c$ $\quad \frac{5}{3}+1$

$\therefore I = -\frac{9}{16}(7-2x)^{8/3} + c$

b) $\int \frac{1}{2}\cos(3x-2)\,\mathrm{d}x$

$I = \int \frac{1}{2}\cos(3x-2)\,dx = \frac{1}{2}\int \cos(3x-2)\,dx$

Using $\int \cos(ax+b)\,dx = \frac{1}{a}\sin(ax+b) + c$

$I = \frac{1}{2}\left[\frac{1}{3}\sin(3x-2)\right] + c$

$\therefore I = \frac{1}{6}\sin(3x-2) + c$

© 2025 Exam Papers Practice. All Rights Reserved

# Reverse Chain Rule

## What is reverse chain rule?

- The **Chain Rule** is a way of differentiating two (or more) functions
- **Reverse Chain Rule** (RCR) refers to **integrating** by **inspection**
  - spotting that chain rule would be used in the reverse (differentiating) process

## How do I know when to use reverse chain rule?

- **Reverse chain rule** is used when we have the **product** of a **composite function** and the **derivative** of its **secondary function**
- Integration is trickier than differentiation; many of the shortcuts do not work
  - For example, in general $\int e^{f(x)}\,\mathrm{d}x \neq \frac{1}{f'(x)}e^{f(x)}$
  - However, this result **is true** if $f(x)$ is linear $(ax+b)$
- Formally, in **function notation**, **reverse chain rule** is used for **integrands** of the form

$$I = \int g'(x)f'(g(x))\,\mathrm{d}x$$

  - this does not have to be strictly true, but '*algebraically*' it should be
    - if **coefficients** do not match '**adjust** and **compensate'** can be used
    - e.g. $5x^2$ is not quite the derivative of $4x^3$
      - the *algebraic* part $(x^2)$ is '*correct*'
      - but the coefficient 5 is '*wrong*'
      - use '**adjust** and **compensate'** to '*correct*' it
- A particularly useful instance of reverse chain rule to recognise is

$$I = \int \frac{f'(x)}{f(x)}\,\mathrm{d}x = \ln|f(x)| + c$$

  - i.e. the **numerator** is (almost) the **derivative** of the **denominator**
  - '**adjust** and **compensate**' may need to be used to deal with any coefficients
    - e.g.

$$I = \int \frac{x^2+1}{x^3+3x}\,\mathrm{d}x = \frac{1}{3}\int 3\frac{x^2+1}{x^3+3x}\,\mathrm{d}x = \frac{1}{3}\int \frac{3x^2+3}{x^3+3x}\,\mathrm{d}x = \frac{1}{3}\ln|x^3+3x| + c$$

## How do I integrate using reverse chain rule?

- If the product **can** be identified, the **integration** can be done "by **inspection**"
  - there may be some "**adjusting** and **compensating**" to do
- Notice a lot of the "**adjust** and **compensate** method" happens mentally
  - this is indicated in the steps below by quote marks

**STEP 1**
Spot the 'main' function

e.g. $I = \int x(5x^2 - 2)^6 \, \mathrm{d}x$

"the main function is $(\ldots)^6$ which would come from $(\ldots)^7$"

**STEP 2**

'**Adjust'** and '**compensate'** any coefficients required in the integral

e.g. " $(\ldots)^7$ would differentiate to $7(\ldots)^6$"

"chain rule says multiply by the derivative of $5x^2 - 2$, which is $10x$"

"there is no '7' or '10' in the integrand so adjust and compensate"

$$I = \frac{1}{7} \times \frac{1}{10} \times \int 7 \times 10 \times x(5x^2 - 2)^6 \, \mathrm{d}x$$

**STEP 3**

**Integrate** and simplify

e.g. $I = \frac{1}{7} \times \frac{1}{10} \times (5x^2 - 2)^7 + c$

$$I = \frac{1}{70}(5x^2 - 2)^7 + c$$

- Differentiation can be used as a means of checking the final answer
- After some practice, you may find Step 2 is not needed
  - Do use it on more awkward questions (negatives and fractions!)
- If the product **cannot** easily be identified, use **substitution**

© 2025 Exam Papers Practice. All Rights Reserved

## Worked example

A curve has the gradient function $f'(x) = 5x^2\sin(2x^3)$.

Find an expression for $f(x)$.

$$f(x) = \int 5x^2 \sin(2x^3)\, dx$$

$$f(x) = 5\int x^2 \sin(2x^3)\, dx$$ Take 5 out as a factor

This is a product, almost in the form $g'(x)\, f(g(x))$

STEP 1: Spot the 'main' function

"the main function is sin (...) which would come from cos (...)"

STEP 2: 'Adjust and compensate' coefficients

"cos (...) would differentiate to −sin (...)"

"$2x^3$ would differentiate to $6x^2$"

$$f(x) = 5 \times -\times \frac{1}{6} \times \int - \times 6 \times x^2 \sin(2x^3)\, dx$$

Compensate adjust

STEP 3: Integrate and simplify

$$\boxed{f(x) = -\frac{5}{6}\cos(2x^3) + c}$$

## Substitution: Reverse Chain Rule

### What is integration by substitution?

- When reverse chain rule is difficult to spot or awkward to use then **integration** by **substitution** can be used
  - **substitution** simplifies the integral by defining an alternative variable (usually $u$) in terms of the original variable (usually $x$)
  - **everything** (including "$\mathrm{d}x$" and **limits** for **definite integrals**) is then substituted which makes the integration much easier

### How do I integrate using substitution?

**STEP 1**
Identify the substitution to be used – it will be the secondary function in the composite function

So $g(x)$ in $f(g(x))$ and $u = g(x)$

**STEP 2**
Differentiate the substitution and rearrange

$\frac{\mathrm{d}u}{\mathrm{d}x}$ can be treated like a fraction
(i.e. "multiply by $\mathrm{d}x$" to get rid of fractions)

**STEP 3**
Replace all parts of the integral
All $x$ terms should be replaced with equivalent $u$ terms, including $\mathrm{d}x$
If finding a **definite integral** change the limits from $x$-values to $u$-values too

**STEP 4**
Integrate and either
substitute $x$ back in
or
evaluate the definte integral using the $u$ limits (either using a GDC or manually)

**STEP 5**
Find $c$, the constant of integration, if needed

- For **definite integrals**, a GDC should be able to process the integral without the need for a substitution
  - be clear about whether working is required or not in a question

© 2025 Exam Papers Practice. All Rights Reserved

## Worked example

a) Find the integral

$$\int \frac{6x+5}{(3x^2+5x-1)^3}\,\mathrm{d}x$$

STEP 1: Identify the substitution

The composite function is $(3x^2+5x-1)^3$

The secondary function of this is $3x^2+5x-1$

$\therefore$ Let $u = 3x^2+5x-1$

STEP 2: Differentiate $u$ and rearrange

$$\frac{du}{dx} = 6x+5$$

$$\therefore du = (6x+5)\,dx$$

STEP 3: Replace all parts of the integral

$$I = \int \frac{6x+5}{(3x^2+5x-1)^2}\,dx = \int \frac{du}{u^3}$$

$$= \int u^{-3}\,du$$

STEP 4: Integrate and substitute $x$ back in

(STEP 5 not needed, evaluating $c$ is not required)

$$I = \frac{u^{-2}}{-2} + c$$

$$I = -\frac{1}{2}(3x^2+5x-1)^{-2} + c$$

$$\boxed{\therefore I = \frac{-1}{2(3x^2+5x-1)^2} + c}$$

© 2024 Exam Papers Practice. All Rights Reserved

b) Evaluate the integral

$$\int_1^2 \frac{6x+5}{(3x^2+5x-1)^3}\,\mathrm{d}x$$

giving your answer as an exact fraction in its simplest terms.

Note that you could use your GDC for this part
Certainly use it to check your answer!

From STEP 3 above, $I = \int_{x=1}^{x=2} u^{-3}\,du$

Change limits too, $x=1,\ u = 3(1)^2 + 5(1) - 1 = 7$
$x=2,\ u = 3(2)^2 + 5(2) - 1 = 21$

STEP 4: Integrate and evaluate

$$I = \left[-\tfrac{1}{2}u^{-2}\right]_7^{21} = \left[-\tfrac{1}{2}(21)^{-2}\right] - \left[-\tfrac{1}{2}(7)^{-2}\right]$$

$$\boxed{\therefore I = \frac{4}{441}}$$

© 2025 Exam Papers Practice. All Rights Reserved

## 5.4.3 Definite Integrals

### Definite Integrals

**What is a definite integral?**

$$\int_a^b \mathrm{f}(x)\ dx = [\mathrm{F}(x)]_a^b = \mathrm{F}(b) - \mathrm{F}(a)$$

- This is known as the **Fundamental Theorem of Calculus**
- ***a*** and ***b*** are called limits
  - ***a*** is the lower limit
  - ***b*** is the upper limit
- $\mathrm{f}(x)$ is the **integrand**
- $\mathrm{F}(x)$ is an **antiderivative** of $\mathrm{f}(x)$
- The **constant** of **integration** ("**+c**") is not needed in **definite integration**
  - "+c" would appear alongside both **F(*a*)** and **F(*b*)**
  - subtracting means the "+c"'s cancel

**How do I find definite integrals analytically (manually)?**

STEP 1
Give the integral a name to save having to rewrite the whole integral every time
If need be, rewrite the integral into an integrable form

$$I = \int_a^b \mathrm{f}(x)\ \mathrm{d}x$$

STEP 2
Integrate without applying the limits; you will not need "+c"
Notation: use square brackets [ ] with limits placed at the end bracket

STEP 3
Substitute the limits into the function and evaluate

© 2024 Exam Papers Practice. All Rights Reserved

## Worked example

a) Show that

$$\int_2^4 3x(x^2-2)\,\mathrm{d}x = 144$$

STEP 1: Name the integral and rewrite into an integratable form

$$I = \int_2^4 (3x^3 - 6x)\,dx$$

STEP 2: Integrate

$$I = \left[\frac{3}{4}x^4 - 3x^2\right]_2^4$$

STEP 3: Evaluate

$$I = \left[\frac{3}{4}(4)^4 - 3(4)^2\right] - \left[\frac{3}{4}(2)^4 - 3(2)^2\right]$$

$$I = 144 - 0$$

$$\boxed{\therefore \int_2^4 3x(x^2-2) = 144}$$

b) Use your GDC to evaluate

$$\int_0^1 3e^{x^2 \sin x}\,\mathrm{d}x$$

giving your answer to three significant figures.

© 2025 Exam Papers Practice. All Rights Reserved

Using GDC,

$$\int_0^1 3e^{x^2 \sin x}\, dx = 3.872957\ldots$$

$$\boxed{\therefore \int_0^1 3e^{x^2 \sin x}\, dx = 3.87 \quad (3\text{ s.f.})}$$

© 2025 Exam Papers Practice. All Rights Reserved

## Properties of Definite Integrals

### Fundamental Theorem of Calculus

$$\int_a^b \mathrm{f}(x)\ dx = [\mathrm{F}(x)]_a^b = \mathrm{F}(b) - \mathrm{F}(a)$$

- Formally,
  - $\mathrm{f}(x)$ is **continuous** in the interval $a \le x \le b$
  - $\mathrm{F}(x)$ is an **antiderivative** of $\mathrm{f}(x)$

### What are the properties of definite integrals?

- Some of these have been encountered already and some may seem obvious ...
  - taking **constant** factors outside the integral
    - $\int_a^b k\mathrm{f}(x)\ \mathrm{d}x = k\int_a^b \mathrm{f}(x)\ \mathrm{d}x$ where $k$ is a constant
    - useful when fractional and/or negative values involved
  - integrating term by term
    - $\int_a^b [\mathrm{f}(x) + \mathrm{g}(x)]\ \mathrm{d}x = \int_a^b \mathrm{f}(x)\ \mathrm{d}x + \int_a^b \mathrm{g}(x)\ \mathrm{d}x$
    - the above works for subtraction of terms/functions too
  - equal upper and lower limits
    - $\int_a^a \mathrm{f}(x)\ dx = 0$
    - on evaluating, this would be a value, subtract itself !
  - swapping limits gives the same, but negative, result
    - $\int_a^b \mathrm{f}(x)\ \mathrm{d}x = -\int_b^a \mathrm{f}(x)\ \mathrm{d}x$
    - compare 8 subtract 5 say, with 5 subtract 8 ...
  - splitting the interval
    - $\int_a^b \mathrm{f}(x)\ \mathrm{d}x = \int_a^c \mathrm{f}(x)\ \mathrm{d}x + \int_c^b \mathrm{f}(x)\ \mathrm{d}x$ where $a \le c \le b$
    - this is particularly useful for areas under multiple curves or areas under the $x$-axis
  - horizontal translations
    - $\int_a^b \mathrm{f}(x)\ \mathrm{d}x = \int_{a-k}^{b-k} \mathrm{f}(x+k)\ \mathrm{d}x$ where $k$ is a constant
    - the graph of $y = \mathrm{f}(x \pm k)$ is a horizontal translation of the graph of $y = \mathrm{f}(x)$ ($\mathrm{f}(x+k)$ translates left, $\mathrm{f}(x-k)$ translates right)

© 2024 Exam Papers Practice. All Rights Reserved

## Worked example

$f(x)$ is a continuous function in the interval $5 \le x \le 15$.

It is known that $\int_5^{10} f(x)\,dx = 12$ and that $\int_{10}^{15} f(x)\,dx = 5$.

a) Write down the values of

i) $\int_7^7 f(x)\,dx$

ii) $\int_{10}^5 f(x)\,dx$

i. $\boxed{\int_7^7 f(x)\,dx = 0}$

"equal limits"

$\int_a^a f(x)\,dx = 0$

ii. $\boxed{\int_{10}^5 f(x)\,dx = -12}$

"swapped limits"

$\int_b^a f(x)\,dx = -\int_a^b f(x)\,dx$

b) Find the values of

i) $\int_5^{15} f(x)\,dx$

ii) $\int_5^{10} 6f(x+5)\,dx$

© 2025 Exam Papers Practice. All Rights Reserved

i. $I = \int_5^{15} f(x)\,dx = \int_5^{10} f(x)\,dx + \int_{10}^{15} f(x)\,dx = 12 + 5 = 17$

"split limits"

$$\int_a^b f(x)\,dx = \int_a^c f(x)\,dx + \int_c^a f(x)\,dx$$

$$\boxed{\therefore \int_5^{15} f(x)\,dx = 17}$$

ii. $I = \int_5^{10} 6f(x+5) = 6\int_5^{10} f(x+5)\,dx$

"factors"

$$\int_a^b kf(x)\,dx = k\int_a^b f(x)\,dx$$

$$I = 6\int_{5+5}^{10+5} f(x)\,dx$$

"horizontal translation"

$$\int_a^b f(x+k)\,dx = \int_{a+k}^{b+k} f(x)\,dx$$

$$I = 6\int_{10}^{15} f(x)\,dx = 6 \times 5 = 30$$

$$\boxed{\therefore \int_5^{10} 6f(x+5)\,dx = 30}$$

© 2025 Exam Papers Practice. All Rights Reserved

## 5.4.4 Further Applications of Integration

### Negative Integrals

- The area under a curve may appear **fully** or **partially** under the x-axis
  - This occurs when the function $f(x)$ takes **negative** values within the boundaries of the area
- The **definite integrals** used to find such **areas**
  - will be **negative** if the area is **fully** under the $x$-axis
  - possibly **negative** if the area is **partially** under the $x$-axis
    - this occurs if the negative area(s) is/are greater than the positive area(s), their **sum** will be **negative**
- When using a GDC use the modulus (absolute value) function so that all definite integrals have a positive value

$$A = \int_a^b |y| \, \mathrm{d}x$$

  - This is given in the **formula booklet**

#### How do I find the area under a curve when the curve is fully under the x-axis?

If the curve lies entirely **below the x-axis**, use definite integration and take the **absolute value**:

$$\text{Area} = \left| \int_a^b f(x)\, dx \right|$$

📌 **Example:**

Let $f(x) = -x^2$ from $x = -2$ to $x = 2$:

1. Integrate:

$$\int_{-2}^{2} -x^2\, dx = -\frac{x^3}{3}\Big|_{-2}^{2}$$

2. Evaluate:

$$= -\frac{8}{3} - \left(-\frac{8}{3}\right) = -\frac{16}{3}$$

3. Area:

$$\left| -\frac{16}{3} \right| = \frac{16}{3}$$

✔ **Key Point:**

Always take the **absolute value** when the curve is below the x-axis to get a **positive area**.

**STEP 1**

Write the expression for the definite integral to find the area as usual

This may involve finding the lower and upper limits from a graph sketch or GDC and f(x) may need to be rewritten in an integrable form

**STEP 2**
The answer to the definite integral will be negative
Area must always be positive so take the modulus (absolute value) of it
e.g. If $I = -36$ then the area would be 36 (square units)

### How do I find the area under a curve when the curve is partially under the x-axis?

- For questions that allow the use of a GDC you can still use

$$A = \int_a^c |f(x)| \, \mathrm{d}x$$

- To find the area analytically (manually) use the following method

**STEP 1**
Split the area into parts - the area(s) that are above the x-axis and the area(s) that are below the x-axis

**STEP 2**
Write the expression for the definite integral for each part (give each part a name, $I_1$, $I_2$, etc)
This may involve finding the lower and upper limits of each part from a graph sketch or a GDC, finding the roots of the function (i.e. where $f(x) = 0$) and rewriting $f(x)$ in an integrable form

**STEP 3**
Find the value of each definite integral separately

**STEP 4**
Find the area by summing the modulus (absolute values) of each integral
(Mathematically this would be written $A = |I_1| + |I_2| + |I_3| + \ldots$)

© 2024 Exam Papers Practice. All Rights Reserved

## Worked example

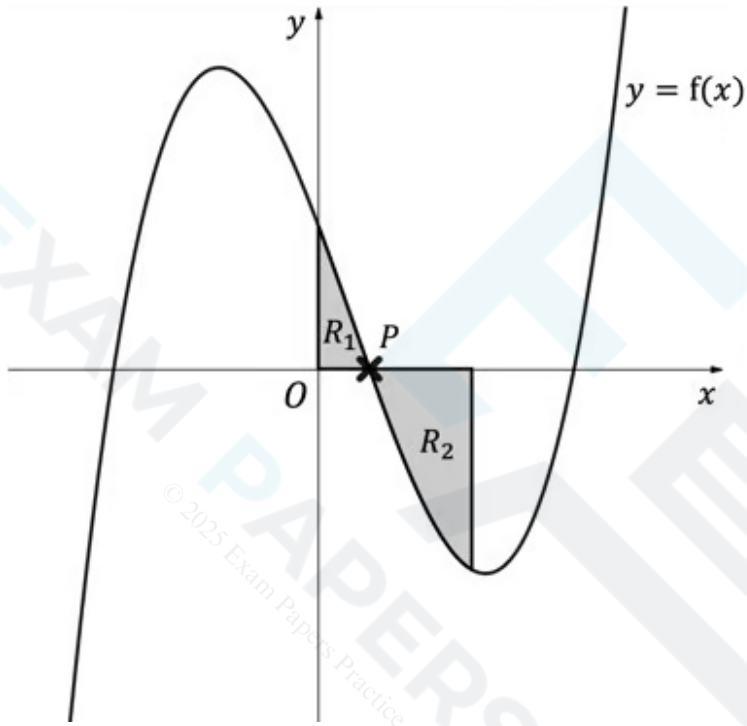

The diagram below shows the graph of $y = f(x)$ where $f(x) = (x+4)(x-1)(x-5)$.

The region $R_1$ is bounded by the curve $y = f(x)$, the $x$-axis and the $y$-axis.

The region $R_2$ is bounded by the curve $y = f(x)$, the x-axis and the line $x = 3$.

a) Determine the coordinates of the point labelled $P$.

a) The $x$-coordinate of P is a root of $f(x)$

$f(x) = 0$

$(x+4)(x-1)(x-5) = 0$

$x = -4,\ x = 1,\ x = 5$

Clearly from the graph, $x = 1$ at point P

$\boxed{\therefore P(1, 0)}$

b) i) Find a definite integral that would help find the area of the shaded region $R_2$ and briefly explain why this would **not** give the area of the region $R_2$.

ii) Find the exact area of the shaded region $R_2$.

© 2025 Exam Papers Practice. All Rights Reserved

b) i)

$$I_2 = \int_1^3 (x+4)(x-1)(x-5)\ dx$$

$R_2$ is underneath the $x$-axis so the value of the definite integral will be negative. Area cannot be negative.

ii) STEP 1:

$$I_2 = \int_1^3 (x+4)(x-1)(x-5)\ dx$$

$$I_2 = \int_1^3 (x^2+3x-4)(x-5)\ dx$$ Rewrite in an integrable form

$$I_2 = \int_1^3 (x^3-2x^2-19x+20)\ dx$$

$$I_2 = \left[\frac{x^4}{4} - \frac{2x^3}{3} - \frac{19x^2}{2} + 20x\right]_1^3$$ Integrate (no need for "+c")

$$I_2 = \left(\frac{3^4}{4} - \frac{2(3)^3}{3} - \frac{19(3)^2}{2} + 20(3)\right) - \left(\frac{1}{4} - \frac{2}{3} - \frac{19}{2} + 20\right)$$

$$I_2 = -\frac{93}{4} - \frac{121}{12}$$

$$I_2 = -\frac{100}{3}$$

STEP 2: $\therefore$ Area of $R_2$, $A_2 = \frac{100}{3}$ square units

c) Find the exact total area of the shaded regions, $R_1$ and $R_2$.

c) STEP 1, 2: $A_1 = I_1 = \int_0^1 (x^3-2x^2-19x+20)\ dx$ Use the relevant results from b) ii)

$$I_1 = \left[\frac{x^4}{4} - \frac{2x^3}{3} - \frac{19x^2}{2} + 20x\right]_0^1$$

STEP 3: $I_1 = \frac{121}{12} - 0$

STEP 4: $\therefore A_1 + A_2 = \frac{121}{12} + \frac{100}{3} = \frac{521}{12}$

$\therefore$ Total area shaded $= \frac{521}{12}$ square units

You can check the final answer using your GDC and the formula (in booklet) $A = \int_a^b |y|\ dx$.

Here, $A = \int_0^3 |(x+4)(x-1)(x-5)|\ dx$

$A = 43.41666...$

(Note that our GDC was not able to produce the exact answer...)

© 2025 Exam Papers Practice. All Rights Reserved

## Area Between a Curve and a Line

- **Areas** whose boundaries include a **curve** and a (non-vertical) **straight line** can be found using integration
  - For an **area** under a **curve** a **definite integral** will be needed
  - For an **area** under a **line** the shape formed will be a **trapezium** or **triangle**
    - **basic area formulae** can be used rather than a definite integral
    - (although a definite integral would still work)
- The **area** required could be the **sum** or **difference** of areas under the curve and line

### How do I find the area between a curve and a line?

**STEP 1**
If not given, sketch the graphs of the curve and line on the same diagram
Use a GDC to help with this step

**STEP 2**
Find the intersections of the curve and the line
If no diagram is given this will help identify the area(s) to be found

**STEP 3**
Determine whether the area required is the sum or difference of the area under the curve and the area under the line
Calculate the area under a curve using a integral of the form

$$\int_a^b y \, \mathrm{d}x$$

Calculate the area under a line using either $A = \frac{1}{2}bh$ for a triangle or $A = \frac{1}{2}h(a+b)$ for a trapezium (y-coordinates will be needed)

**STEP 4**
Evaluate the definite integrals and find their sum or difference as necessary to obtain the area required

## Worked example

The region $R$ is bounded by the curve with equation $y = 10x - x^2 - 16$ and the line with equation $y = 8 - x$.

$R$ lies entirely in the first quadrant.

a) Using your GDC, or otherwise, sketch the graphs of the curve and the line on the same diagram. Identify and label the region $R$ on your sketch and use your GDC to find the $x$-coordinates of the points of intersection between the curve and the line.

STEP 1:

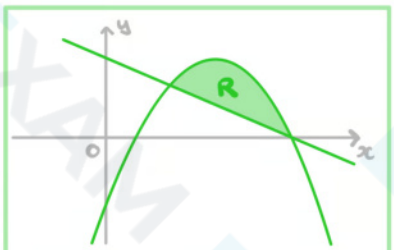


STEP 2: Points of intersection are $(3, 5)$ and $(8, 0)$

b) i) Write down an integral that would find the area of the region $R$.

ii) Find the area of the region $R$.

i) STEP 3: Curve is 'upper' boundary of R

$\therefore\ y_1 = 10x - x^2 - 16$

$y_2 = 8 - x$

$y_1 - y_2 = 10x - x^2 - 16 - (8 - x) = 11x - x^2 - 24$

$\therefore$ Area of R, $A_R = \int_3^8 (11x - x^2 - 24)\,dx$

ii) STEP 4:

$A_R = \int_3^8 (11x - x^2 - 24)\,dx$

$A_R = \left[\frac{11x^2}{2} - \frac{x^3}{3} - 24x\right]_3^8$

$A_R = \left[\frac{11(8)^2}{2} - \frac{(8)^3}{3} - 24(3)\right] - \left[\frac{11(3)^2}{2} - \frac{(3)^3}{3} - 24(3)\right]$

$A_R = -\frac{32}{3} - -\frac{63}{2}$

$\therefore$ Area of region R is $\frac{125}{6}$ square units

© 2024 Exam Papers Practice. All Rights Reserved

## Area Between 2 Curves

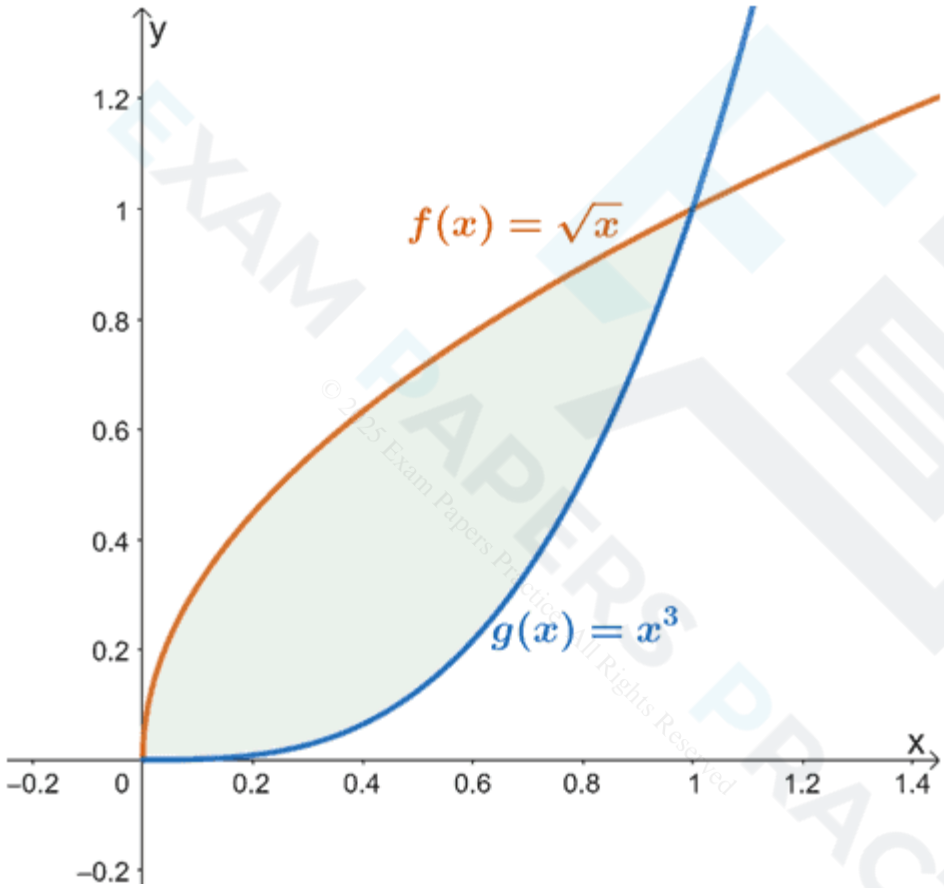

- **Areas** whose boundaries include **two curves** can be found by integration
  - The **area between two curves** will be the **difference** of the areas under the two curves
    - both areas will require a **definite integral**
  - Finding points of intersection may involve a more awkward equation than solving for a curve and a line

### How do I find the area between two curves?

**STEP 1**
If not given, sketch the graphs of both curves on the same diagram
Use a GDC to help with this step

**STEP 2**
Find the intersections of the two curves
If no diagram is given this will help identify the area(s) to be found

© 2025 Exam Papers Practice. All Rights Reserved

**STEP 3**

For each area (there may only be one) determine which curve is the 'upper' boundary

For each area, write a definite integral of the form

$$\int_a^b (y_1 - y_2)\,\mathrm{d}x$$

where $y_1$ is the function for the 'upper' boundary and $y_2$ is the function for the 'lower' boundary

Be careful when there is more than one region – the 'upper' and 'lower' boundaries will swap

**STEP 4**

Evaluate the definite integrals and sum them up to find the total area

(Step 3 means no definite integral will have a negative value)

© 2025 Exam Papers Practice. All Rights Reserved

## Worked example

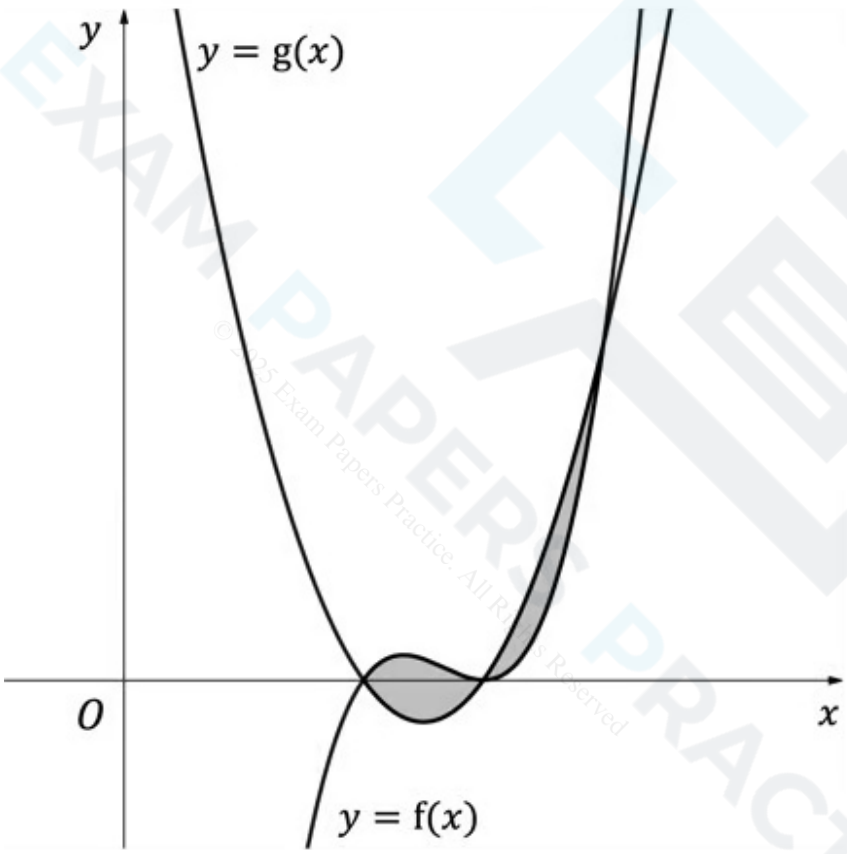

The diagram below shows the curves with equations $y = \mathrm{f}(x)$ and $y = g(x)$ where

$$\mathrm{f}(x) = (x-2)(x-3)^2$$

$$\mathrm{g}(x) = x^2 - 5x + 6$$

Find the area of the shaded region.

© 2025 Exam Papers Practice. All Rights Reserved

STEP 1: Sketch of graph given

STEP 2: Two intersections are the roots of $f(x)$

$f(x) = (x-2)(x-3)^2 = 0$ at $x = 2$, $(y=0)$

and $x = 3$ $(y=0)$

Solve $f(x) = g(x)$ to find the other intersection

$(x-2)(x-3)^2 = x^2 - 5x + 6$

$(x-2)(x-3)^2 = (x-2)(x-3)$

$x - 3 = 1$

$x = 4$, $y = (4-2)(4-3) = 2$

STEP 3: The area, $A_1$ of the first region is given by

$$A_1 = \int_2^3 \left[(x-2)(x-3)^2 - (x^2 - 5x + 6)\right] dx$$

$$A_1 = \int_2^3 (x-2)(x-3)\left[(x-3) - 1\right] dx$$ Factorise $(x-2)(x-3)$

$$A_1 = \int_2^3 (x^2 - 5x + 6)(x-4) \, dx$$

$$A_1 = \int_2^3 (x^3 - 9x^2 + 26x - 24) \, dx$$

$$A_1 = \left[\frac{x^4}{4} - 3x^3 + 13x^2 - 24x\right]_2^3$$

$$A_1 = \left(\frac{(3)^4}{4} - 3(3)^3 + 13(3)^2 - 24(3)\right) - \left(\frac{(2)^4}{4} - 3(2)^3 + 13(2)^2 - 24(2)\right)$$

$$A_1 = -\frac{63}{4} - -16 = \frac{1}{4}$$

For $A_2$, the 'upper' and 'lower' boundaries swap

$$A_2 = \int_3^4 \left[(x^2 - 5x + 6) - (x-2)(x-3)^2\right] dx$$

$$A_2 = \int_3^4 (x-2)(x-3)\left[1 - (x-3)\right] dx$$

$$A_2 = \int_3^4 (x^2 - 5x + 6)(4 - x) \, dx$$

$$A_2 = \int_3^4 (-x^3 + 9x^2 - 26x + 24) \, dx$$

$$A_2 = \left[-\frac{x^4}{4} + 3x^3 - 13x^2 + 24x\right]_3^4$$

$$A_2 = \left(-\frac{(4)^4}{4} + 3(4)^3 - 13(4)^2 + 24(4)\right) - \left(-\frac{(3)^4}{4} + 3(3)^3 - 13(3)^2 + 24(3)\right)$$

$$A_2 = 16 - \frac{63}{4} = \frac{1}{4}$$

Total area is $A_1 + A_2$

$\therefore$ Area of shaded region is $\frac{1}{2}$ square unit

© 2025 Exam Papers Practice. All Rights Reserved