DP IB Maths: AI SL

5.1 Differentiation

Contents

- 5.1.1 Introduction to Differentiation
- 5.1.2 Applications of Differentiation
- 5.1.3 Modelling with Differentiation

© 2025 Exam Papers Practice. All Rights Reserved

5.1.1 Introduction to Differentiation

Introduction to Derivatives

- Before introducing a **derivative**, an understanding of a **limit** is helpful

What is a limit?

- The **limit** of a **function** is the value a function (of x) approaches as x approaches a particular value from either side
  - Limits are of interest when the function is undefined at a particular value
  - For example, the function $f(x) = \dfrac{x^4 - 1}{x - 1}$ will approach a limit as x approaches 1 from both below and above but is undefined at $x = 1$ as this would involve dividing by zero

What might I be asked about limits?

- You may be asked to predict or estimate limits from a table of function values or from the graph of $y = f(x)$
- You may be asked to use your GDC to plot the graph and use values from it to estimate a limit

What is a derivative?

- **Calculus** is about **rates** of **change**
  - the way a car's position on a road changes is its speed
  - the way the car's speed changes is its acceleration
- The **gradient** (rate of change) of a (non-linear) **function** varies with x
- The **derivative** of a function is a function that relates the gradient to the value of x
- It is also called the **gradient function**

What is the notation for derivatives?

- For the function $y = f(x)$ the **derivative**, with respect to x, would be written as

$$\frac{\mathrm{d}y}{\mathrm{d}x} = f'(x)$$

- Different variables may be used
  - e.g. If $V = f(s)$ then $\dfrac{\mathrm{d}V}{\mathrm{d}s} = f'(s)$

© 2024 Exam Papers Practice. All Rights Reserved

Worked example

The graph of $y = f(x)$ where $f(x) = x^3 - 2$ passes through the points $P(2, 6)$, $A(2.3, 10.167)$, $B(2.1, 7.261)$ and $C(2.05, 6.615125)$.

a) Find the gradient of the chords $[PA]$, $[PB]$ and $[PC]$.

Gradient of a line (chord) is " $\frac{y_2 - y_1}{x_2 - x_1}$ "

[PA]: $\frac{10.167 - 6}{2.3 - 2} = 13.89$

[PB]: $\frac{7.261 - 6}{2.1 - 2} = 12.61$

[PC]: $\frac{6.615125 - 6}{2.05 - 2} = 12.3$

Gradient of chords are: [PA] 13.89
[PB] 12.61
[PC] 12.3025

b) Estimate the gradient of the tangent to the curve at the point P.

There will be a limit the gradient of the chord reaches as the difference in the x-coordinates approaches zero.

Estimate of gradient of tangent at $x = 2$ is 12

© 2025 Exam Papers Practice. All Rights Reserved

Differentiating Powers of x

What is differentiation?

- **Differentiation** is the process of finding an expression of the **derivative** (**gradient function**) from the expression of a function

How do I differentiate powers of x?

- **Powers** of x are **differentiated** according to the following formula:
  - If $f(x) = x^n$ then $f'(x) = nx^{n-1}$ where $n \in \mathbb{Z}$
  - This is given in the **formula booklet**
- If the power of x is **multiplied** by a **constant** then the derivative is also multiplied by that constant
  - If $f(x) = ax^n$ then $f'(x) = anx^{n-1}$ where $n \in \mathbb{Z}$ and a is a constant
- The **alternative notation** (to $f'(x)$) is to use $\frac{dy}{dx}$
  - If $y = ax^n$ then $\frac{dy}{dx} = anx^{n-1}$
    - e.g. If $y = -4x^5$ then $\frac{dy}{dx} = -4 \times 5x^{5-1} = -20x^4$
- Don't forget these **two** special cases:
  - If $f(x) = ax$ then $f'(x) = a$
    - e.g. If $y = 6x$ then $\frac{dy}{dx} = 6$
  - If $f(x) = a$ then $f'(x) = 0$
    - e.g. If $y = 5$ then $\frac{dy}{dx} = 0$
  - These allow you to differentiate **linear terms** in x and **constants**
- Functions involving **fractions** with **denominators** in terms of x will need to be rewritten as **negative powers** of x first
  - If $f(x) = \frac{4}{x}$ then rewrite as $f(x) = 4x^{-1}$ and differentiate

How do I differentiate sums and differences of powers of x?

- The formulae for differentiating powers of x apply to **all integer** powers so it is possible to differentiate any expression that is a **sum** or **difference** of **powers** of x
  - e.g. If $f(x) = 5x^4 + 2x^3 - 3x + 4$ then
    $f'(x) = 5 \times 4x^{4-1} + 2 \times 3x^{3-1} - 3 + 0$

© 2024 Exam Papers Practice. All Rights Reserved

$$f'(x) = 20x^3 + 6x^2 - 3$$

- **Products** and **quotients cannot** be differentiated in this way so would need **expanding/simplifying** first
  - e.g. If $f(x) = (2x-3)(x^2-4)$ then expand to $f(x) = 2x^3 - 3x^2 - 8x + 12$ which **is** a **sum/difference** of powers of x and can be differentiated

Worked example

The function $f(x)$ is given by

$$f(x) = x^3 - 2x^2 + 3 - \frac{4}{x^3}$$

Find the derivative of $f(x)$.

Rewrite f(x) so <u>every</u> term is a power of x

$f(x) = x^3 - 2x^2 + 3 - 4x^{-3}$

Differentiate by applying the formula (3 is a special case)

$f'(x) = 3x^2 - 4x + 12x^{-4}$

nx^{n-1} $\quad$ anx^{n-1} $\quad$ take care with negatives

$$\boxed{\therefore\ f'(x) = 3x^2 - 4x + \frac{12}{x^4}}$$

© 2024 Exam Papers Practice. All Rights Reserved

5.1.2 Applications of Differentiation

Finding Gradients

How do I find the gradient of a curve at a point?

- The **gradient of a curve** at a point is the **gradient of the tangent** to the curve at that point
- **Find the gradient** of a curve at a point by **substituting the value of x** at that point into the curve's **derivative function**
- For example, if $f(x) = x^2 + 3x - 4$
  - then $f'(x) = 2x + 3$
  - and the gradient of $y = f(x)$ when $x = 1$ is $f'(1) = 2(1) + 3 = 5$
  - and the gradient of $y = f(x)$ when $x = -2$ is $f'(-2) = 2(-2) + 3 = -1$
- Although your GDC won't find a derivative function for you, it is possible to use your **GDC** to **evaluate the derivative** of a function at a point, using $\frac{d}{dx}(\square)_{x=\square}$

© 2025 Exam Papers Practice. All Rights Reserved

Worked example

A function is defined by $f(x) = x^3 + 6x^2 + 5x - 12$.

(a) Find $f'(x)$.

Find $f'(x)$ by differentiating

$f'(x) = 3x^2 + 2 \times 6x^1 + 5x^0$

$$\boxed{f'(x) = 3x^2 + 12x + 5}$$

(b) Hence show that the gradient of $y = f(x)$ when $x = 1$ is 20.

Substitute $x = 1$ into $f'(x)$

$f'(1) = 3(1)^2 + 12(1) + 5$

$= 3 + 12 + 5$

$$\boxed{f'(1) = 20}$$

(c)

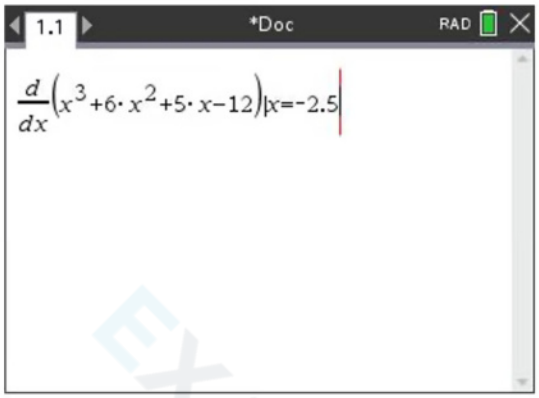

Find the gradient of $y = f(x)$ when $x = -2.5$.

© 2025 Exam Papers Practice. All Rights Reserved

Use the GDC to evaluate the derivative of $f(x)$ at $x = -2.5$

$\boxed{f'(-2.5) = -6.25}$

© 2025 Exam Papers Practice. All Rights Reserved

Increasing & Decreasing Functions

What are increasing and decreasing functions?

- A function, f(x), is **increasing** if **f'(x) > 0**
  - This means the value of the function ('output') increases as x increases
- A function, f(x), is **decreasing** if **f'(x) < 0**
  - This means the value of the function ('output') decreases as x increases
- A function, f(x), is **stationary** if **f'(x) = 0**

How do I find where functions are increasing, decreasing or stationary?

- To identify the **intervals** on which a function is increasing or decreasing
  STEP 1 Find the derivative **f'(x)**
  STEP 2 Solve the inequalities **f'(x) > 0** (for increasing intervals) and/or **f'(x) < 0** (for decreasing intervals)

- Most functions are a combination of increasing, decreasing and stationary
  - a range of values of x (**interval**) is given where a function satisfies each condition
  - e.g. The function $f(x) = x^2$ has **derivative** $f'(x) = 2x$ so
    - $f(x)$ is **decreasing** for $x < 0$
    - $f(x)$ is **stationary** at $x = 0$
    - $f(x)$ is **increasing** for $x > 0$

© 2024 Exam Papers Practice. All Rights Reserved

Worked example

$f(x) = x^2 - x - 2$

a) Determine whether $f(x)$ is increasing or decreasing at the points where $x = 0$ and $x = 3$.

Differentiate

$f'(x) = 2x - 1$

At $x = 0$, $f'(0) = 2 \times 0 - 1 = -1 < 0$ $\therefore$ decreasing

At $x = 3$, $f'(3) = 2 \times 3 - 1 = 5 > 0$ $\therefore$ increasing

$\therefore$ At $x = 0$, $f(x)$ is decreasing

At $x = 3$, $f(x)$ is increasing

b) Find the values of x for which $f(x)$ is an increasing function.

$f(x)$ is increasing when $f'(x) > 0$

$f'(x) > 0$

$2x - 1 > 0$

$x > \frac{1}{2}$

$\therefore$ $f(x)$ is increasing for $x > \frac{1}{2}$

© 2025 Exam Papers Practice. All Rights Reserved

Tangents & Normals

What is a tangent?

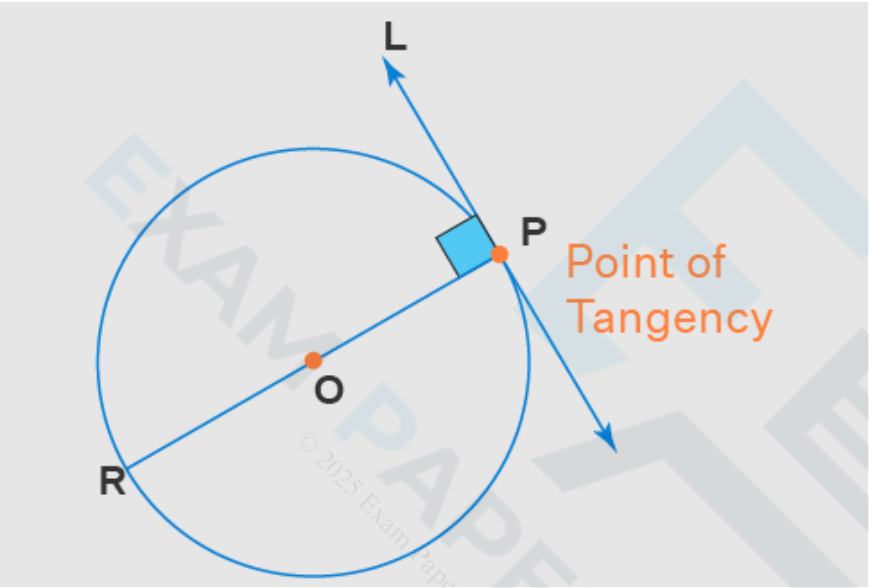

- At any point on the graph of a (non-linear) **function**, the **tangent** is the straight line that **touches** the graph at a point **without crossing** through it
- Its **gradient** is given by the **derivative function**

How do I find the equation of a tangent?

- To find the **equation of a straight line**, a **point** and the **gradient** are needed
- The **gradient**, m, of the **tangent** to the function $y = f(x)$ at (x_1, y_1) is $\boldsymbol{f'(x_1)}$
- Therefore find the **equation** of the **tangent** to the function $y = f(x)$ at the point (x_1, y_1) by substituting the gradient, $f'(x_1)$, and point (x_1, y_1) into $y - y_1 = m(x - x_1)$, giving:
  - $y - y_1 = \boldsymbol{f'(x_1)}(x - x_1)$
- (You could also substitute into $y = mx + c$ but it is usually quicker to substitute into $y - y_1 = m(x - x_1)$)

What is a normal?

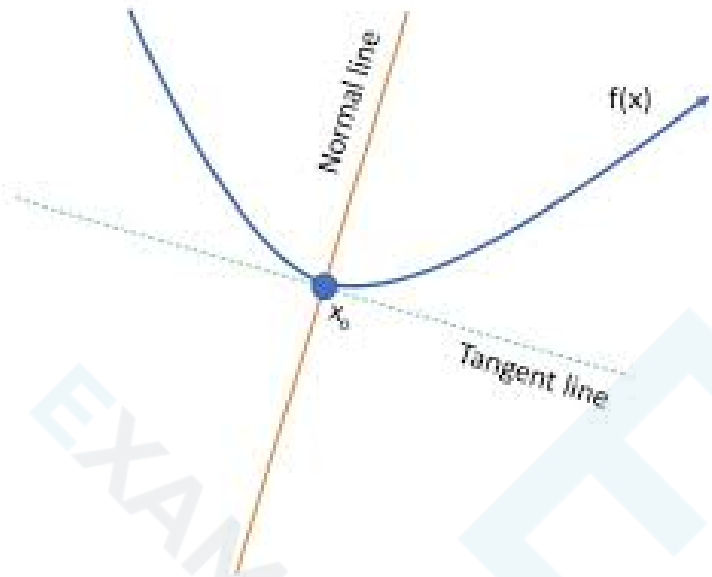

- At any point on the graph of a (non-linear) function, the **normal** is the straight line that passes through that point and is **perpendicular** to the **tangent**

© 2025 Exam Papers Practice. All Rights Reserved

How do I find the equation of a normal?

- The **gradient** of the **normal** to the function $y = f(x)$ at (x_1, y_1) is $\dfrac{-1}{f'(x_1)}$
- Therefore find the **equation** of the **normal** to the function $y = f(x)$ at the point (x_1, y_1) by using

$$y - y_1 = \frac{-1}{f'(x_1)}(x - x_1)$$

© 2025 Exam Papers Practice. All Rights Reserved

Worked example

The function $f(x)$ is defined by

$$f(x) = 2x^4 + \frac{3}{x^2} \qquad x \neq 0$$

a) Find an equation for the tangent to the curve $y = f(x)$ at the point where $x = 1$, giving your answer in the form $y = mx + c$.

First find $f'(x)$ by differentiating

$f(x) = 2x^4 + 3x^{-2}$ Rewrite as powers of x

$f'(x) = 8x^3 - 6x^{-3}$

For a tangent, "$y - y_1 = f(a)(x - x_1)$"

At $x = 1$, $y = 2(1)^4 + \frac{3}{(1)^2} = 5$

$f'(1) = 8(1)^3 - \frac{6}{(1)^3} = 2$

$\therefore \; y - 5 = 2(x - 1)$

$\boxed{\text{Tangent at } x = 1, \text{ is } y = 2x + 3}$

b) Find an equation for the normal at the point where $x = 1$, giving your answer in the form $ax + by + d = 0$, where a, b and d are integers.

© 2025 Exam Papers Practice. All Rights Reserved

For a normal, "$y - y_1 = \frac{-1}{f'(a)}(x - x_1)$"

Using results from part (a):

$$y - 5 = \frac{-1}{2}(x - 1)$$

$$y = -\frac{1}{2}x + \frac{11}{2}$$

$$2y = -x + 11$$

$\therefore$ Equation of normal is $x + 2y - 11 = 0$

© 2025 Exam Papers Practice. All Rights Reserved

Local Minimum & Maximum Points

What are local minimum and maximum points?

- Local **minimum** and **maximum** points are two types of **stationary** point
  - The **gradient function** (derivative) at such points equals zero
    i.e. $f'(x) = 0$
- A **local minimum** point, $(x,\ f(x))$ will be the **lowest** value of $f(x)$ in the **local** vicinity of the value of x
  - The function may reach a **lower** value further afield
- Similarly, a **local maximum** point, $(x,\ f(x))$ will be the **greatest** value of $f(x)$ in the **local** vicinity of the value of x
  - The function may reach a **greater** value further afield
- The graphs of many functions tend to infinity for large values of x
  (and/or minus infinity for large negative values of x)
- The **nature** of a stationary point refers to whether it is a local **minimum** or local **maximum** point

How do I find the coordinates and nature of stationary points?

- The instructions below describe how to find **local minimum** and **maximum points** using a **GDC** on the graph of the function $y = f(x)$.

STEP 1
Plot the graph of $y = f(x)$
Sketch the graph as part of the solution

STEP 2
Use the options from the graphing screen to "solve for minimum"
The GDC will display the x and y coordinates of the first minimum point
Scroll onwards to see there are anymore minimum points
Note down the coordinates and the type of stationary point

STEP 3
Repeat **STEP 2** but use "solve for maximum" on your GDC

- In **STEP 2** the **nature** of the stationary point should be easy to tell from the graph
  - a local **minimum** changes the function from **decreasing** to **increasing**
    - the gradient changes from **negative** to **positive**
  - a local **maximum** changes the function from **increasing** to **decreasing**
    - the gradient changes from **positive** to **negative**

© 2025 Exam Papers Practice. All Rights Reserved

Worked example

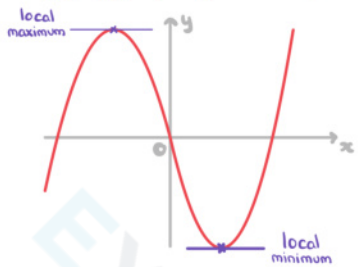

Find the stationary points of $f(x) = x(x^2 - 27)$, and state their nature.

Plot the graph of $y = x(x^2-27)$ on GDC and sketch here.

$\therefore$ Stationary points are

$(3, -54)$ LOCAL MINIMUM POINT
$(-3, 54)$ LOCAL MAXIMUM POINT

© 2025 Exam Papers Practice. All Rights Reserved

5.1.3 Modelling with Differentiation

Modelling with Differentiation

What can be modelled with differentiation?

- Recall that **differentiation** is about the **rate** of **change** of a function and provides a way of finding **minimum** and **maximum** values of a function
- Anything that involves **maximising** or **minimising** a quantity can be modelled using differentiation; for example
  - **minimising** the cost of raw materials in manufacturing a product
  - the **maximum** height a football could reach when kicked
- These are called **optimisation** problems

What modelling assumptions are used in optimisation problems?

- The quantity being **optimised** needs to be dependent on a **single** variable
  - If other variables are initially involved, **constraints** or **assumptions** about them will need to be made; for example
    - minimising the cost of the **main** raw material – timber in manufacturing furniture say – the cost of screws, glue, varnish, etc can be fixed or considered **negligible**
  - Other **modelling assumptions** may have to be made too; for example
    - ignoring air resistance and wind when modelling the path of a kicked football

How do I solve optimisation problems?

- In optimisation problems, letters other than x, y and f are often used including capital letters
  - V is often used for volume, S for surface area
  - r for radius if a circle, cylinder or sphere is involved
- **Derivatives** can still be found but be clear about which variable is independent (x) and which is dependent (y)
  - a GDC may always use x and y but ensure you use the correct variable throughout your working and final answer
- Problems often start by **linking two connected** quantities together – for example **volume** and **surface area**
  - where more than one variable is involved, **constraints** will be given such that the quantity of interest can be rewritten in terms of a **single** variable
- Once the quantity of interest is written as a function of a **single** variable, **differentiation** can be used to **maximise** or **minimise** the quantity as required

STEP 1

Rewrite the quantity to be optimised as a single variable, using any constraints given in the question

STEP 2

Use your GDC to find the (local) maximum or minimum points as required

Exam Papers Practice - All Rights Reserved

Plot the graph of the function and use the graphing features of the GDC to "solve for minimum/maximum" as required

STEP 3

Note down the solution from your GDC and interpret the answer(s) in the context of the question

Examiner Tip

- The first part of rewriting a quantity as a single variable is often a "show that" question – this means you may still be able to access later parts of the question even if you can't do this bit

© 2025 Exam Papers Practice. All Rights Reserved

Worked example

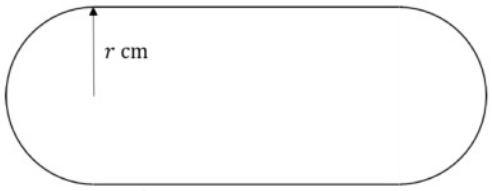

A large allotment bed is being designed as a rectangle with a semicircle on each end, as shown in the diagram below.

The total area of the bed is to be $100\pi \text{ m}^2$.

a) Show that the perimeter of the bed is given by the formula

$$P = \pi\left(r + \frac{100}{r}\right)$$

© 2025 Exam Papers Practice. All Rights Reserved

The width of the rectangle is $2r$ m and its length L m
The AREA of the bed, 100π m^2 is given by

$$\underbrace{\tfrac{1}{2}\pi r^2}_{\text{semi-circle}} + \underbrace{2rL}_{\text{rectangle}} + \underbrace{\tfrac{1}{2}\pi r^2}_{\text{semi-circle}} = \underbrace{100\pi}_{\text{total area (this is the constraint)}}$$

$$\therefore \pi r^2 + 2rL = 100\pi$$

$$2rL = 100\pi - \pi r^2$$

Write L in terms of r

$$L = \frac{50\pi}{r} - \frac{\pi}{2}r$$

The PERIMETER of the bed is

$$P = \underbrace{\pi r + \pi r}_{\text{semi-circular arcs}} + \underbrace{2L}_{\text{two straight lengths}}$$

Use L from the area constraint to write P in terms of r only

$$P = 2\pi r + 2\left(\frac{50\pi}{r} - \frac{\pi}{2}r\right)$$

$$P = \pi r + \frac{100\pi}{r}$$

$$\boxed{\therefore P = \pi\left(r + \frac{100}{r}\right)}$$

© 2024 Exam Papers Practice. All Rights Reserved

b) Find $\frac{\mathrm{d}P}{\mathrm{d}r}$.

Rewrite P as powers of r

$$P = \pi\left(r + 100r^{-1}\right)$$

$$\frac{dP}{dr} = \pi\left(1 - 100r^{-2}\right)$$

$$\boxed{\therefore \frac{dP}{dr} = \pi\left(1 - \frac{100}{r^2}\right)}$$

c)

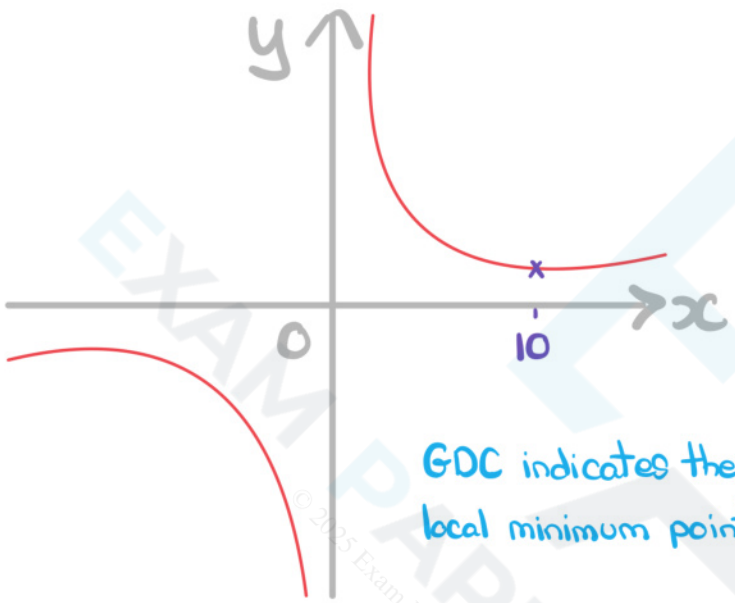

Find the value of r that minimises the perimeter.

© 2025 Exam Papers Practice. All Rights Reserved

Use GDC to plot $y = \pi\left(x + \frac{100}{x}\right)$ and sketch the result

GDC indicates the ONLY local minimum point is at $x = 10$

$\therefore$ The value of r that minimises the perimeter is $r = 10$

d) Hence find the minimum perimeter.

© 2025 Exam Papers Practice. All Rights Reserved

The minimum perimeter will be the y-coordinate of the local minimum point found in part (c)

From GDC, $y = 62.831\,853...$ (when $x = 10$)

$\therefore$ Minimum perimeter is 62.8 m (3 s.f.)

© 2025 Exam Papers Practice. All Rights Reserved