4.1 Statistics Toolkit

Question Paper

Course	DP IB Maths
Section	4. Statistics & Probability
Topic	4.1 Statistics Toolkit
Difficulty	Medium

Exam Papers Practice

To be used by all students preparing for DP IB Maths AA SL
Students of other boards may also find this useful

Question 1a

Every week an orangutan sanctuary measures the weight of each of its orangutans.

The weights, to the nearest kg, of **ALL** their 18 adult males are listed below:

52, 57, 63, 80, 56, 66, 101, 68, 55, 96, 70, 62, 66, 64, 99, 91, 55, 92

Using a convenience sample of size six, calculate the mean weight of the male orangutans from the data set above.

[2 marks]

Question 1b

Starting from the third data value, take a systematic sample of size six and re-calculate the mean weight of the male orangutans from the data set above.

[2 marks]

Question 1c

Compare your results from parts (a) and (b) and state, with a reason, which sampling method is more reliable.

[2 marks]

Exam Papers Practice

Question 2a

A supermarket wants to gather data from its shoppers on how far they have travelled to shop there. One lunchtime an employee is stationed at the door of the shop for half an hour and instructed to ask every customer how far they have travelled.

(i)
State the sampling method the employee is using.

(ii)
Give one advantage and one disadvantage of using this method.

[3 marks]

Question 2b

State and briefly describe an alternative method of non-random sampling that the employee could use to obtain the required data for a sample of 30 customers.

[2 marks]

Exam Papers Practice

Question 3

A pharmacy sells face masks in a variety of sizes. Their sales over a week are recorded in the table below:

	Kids		Adults			
Size	Small	Large	S	M	L	XL
Frequency f	29	4	8	24	15	4

(i)
Write down the mode for this data.

(ii)
Explain why, in this case, the mode from part (i) would not be particularly helpful to the shop owner when reordering masks.

(iii)
Given that the shop is open every day of the week, calculate the mean number of masks sold per day.

[4 marks]

Exam Papers Practice

Question 4

The lengths (l cm) of a sample of nine otters, measured to the nearest centimetre by a wildlife research team, are:

76 77 91 65 63 83 92 61 88

Calculate the mean and standard deviation of the nine recorded lengths.

[3 marks]

Question 5a

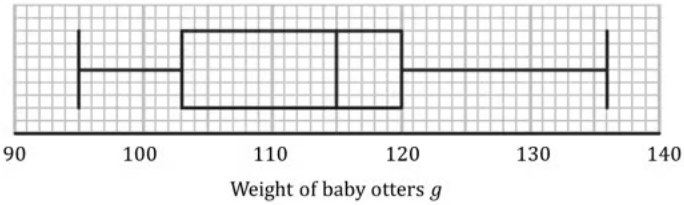

Jeanette works for a conservation charity who rescue orphaned otters. Over many years she records the weight (g) of each otter when it first arrives. The data is illustrated in the following box and whisker diagram:

Using the box plot above:

(i)
Write down the median weight of the otters.

(ii)
Write down the lower quartile.

(iii)
Find the interquartile range.

[4 marks]

Exam Papers Practice

Question 5b

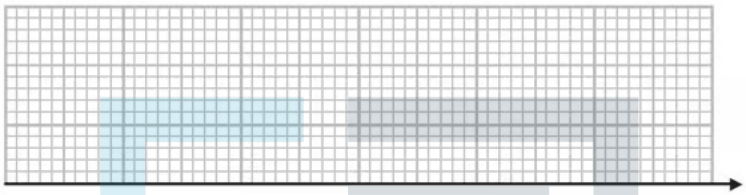

Otters are then weighed weekly to track their growth. Summary data on the weights (g) of otters after one month is shown in the table below:

	Weight g
Smallest weight	125
Range	48
Median	152
Upper Quartile	164
Interquartile Range	33

On the grid, draw a box plot for the information given above.

[3 marks]

Exam Papers Practice

Question 6a

The heights, in metres, of a flock of 20 flamingos are recorded and shown below:

0.4 0.9 1.0 1.0 1.2 1.2 1.2 1.2 1.2 1.2

1.3 1.3 1.3 1.4 1.4 1.4 1.4 1.5 1.5 1.6

An outlier is an observation that falls either more than 1.5 × (interquartile range) above the upper quartile or less than 1.5 × (interquartile range) below the lower quartile.

(i)
Find the values of Q_1, Q_2 and Q_3.

(ii)
Find the interquartile range.

(iii)
Identify any outliers.

[4 marks]

Exam Papers Practice

Question 6b

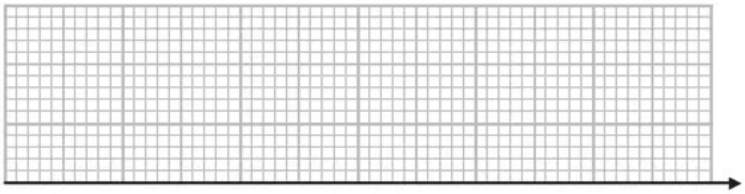

Using your answers to part (a), draw a box plot for the data.

[3 marks]

Question 7a

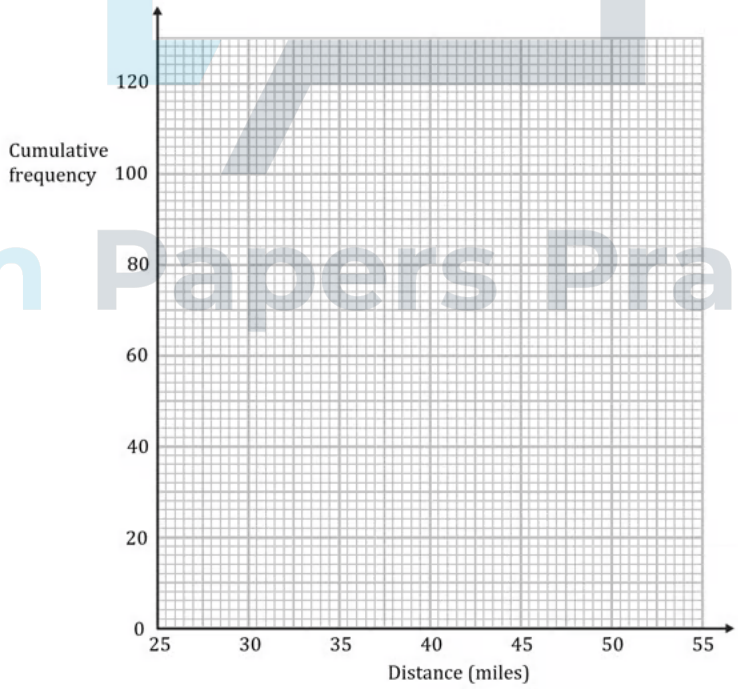

120 competitors enter an elimination race for charity. Runners set off from the same start running as many laps of the course as possible. Their total distance is tracked and the competitor who runs the furthest over a 6–hour period is the winner. The distances runners achieved are recorded in the table below:

Distance d (miles)	Frequency f
$25 \le d < 30$	8
$30 \le d < 35$	10
$35 \le d < 40$	32
$40 \le d < 45$	54
$45 \le d < 50$	10
$50 \le d < 55$	6

On the grid below, draw a cumulative frequency graph for the information in the table.

[3 marks]

Exam Papers Practice

Question 7b

Use your graph to find an estimate for the median and interquartile range.

[3 marks]

Question 8a

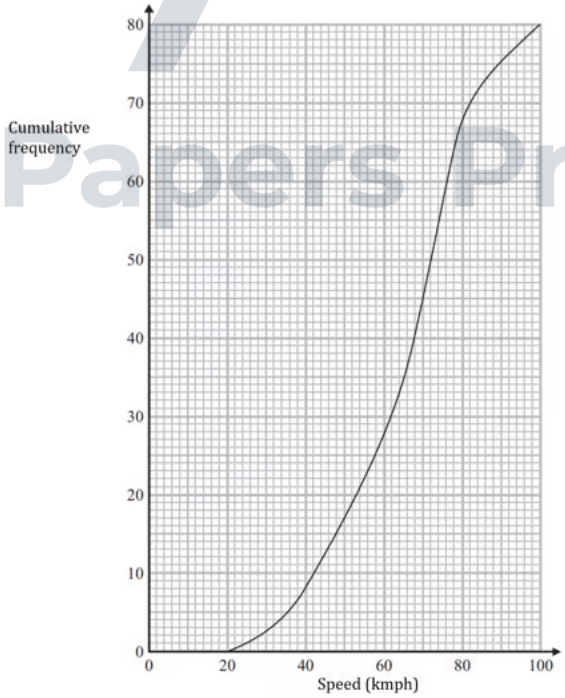

Police check the speed of vehicles travelling along a stretch of highway. The cumulative frequency curve below summarises the data for the speeds, in kmph, of 80 vehicles:

Use the graph to find an estimate for the median speed.

Exam Papers Practice

[2 marks]

Question 8b

The speed limit for this section of road is 80 kmph.

Vehicles travelling above the speed limit are issued with a speeding ticket. Those travelling more than 10% over the speed limit are pulled over. Use the graph to estimate the percentage of vehicles that the police pull over.

[3 marks]

Question 9a

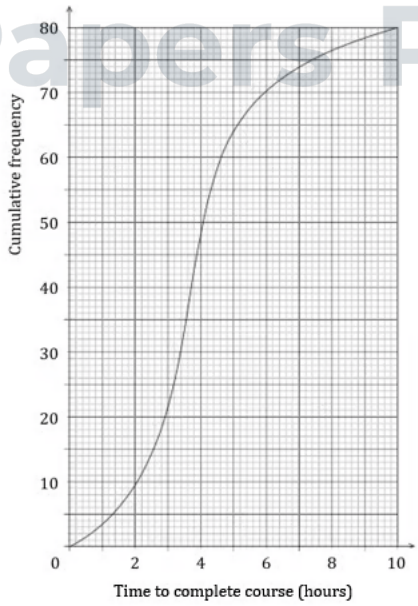

The following cumulative frequency curve shows the number of hours, h, students took to complete their online driving course. The data is taken from 80 students, randomly selected from a large sample over a 12 month period.

Exam Papers Practice

Find the median number of hours spent completing the online driving course.

[2 marks]

Question 9b

Find the number of students whose online course time was within 1 hour of the median.

[2 marks]

Question 9c

Calculate the interquartile range.

[2 marks]

Exam Papers Practice

Question 9d

The same information is represented by the following table.

Hours, h	$0 < h \leq 2$	$2 < h \leq 4$	$4 < h \leq 7$	$7 < h \leq 10$
Frequency	9	p	q	6

Find the value of p and the value of q

[3 marks]

Question 9e

It is known that 10% of students take longer than d hours to complete the online driving course.

Find the value of d

[3 marks]

Question 9f

It is known that over a 12 month period, 4000 students in total sat the online driving course.

Estimate the number of students over a 12 month period who took less than 3 hours to complete the course.

[3 marks]

Exam Papers Practice