Centre No.						Paper Reference							Surname	Initial(s)
Candidate No.						1	3	8	0	/	3	H	Signature	

Paper Reference(s)

1380/3H

Examiner's use only

Team Leader's use only

Edexcel GCSE

Mathematics (Linear) – 1380

Paper 3 (Non-Calculator)

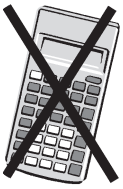

Higher Tier

Monday 7 June 2010 – Afternoon

Time: 1 hour 45 minutes

Materials required for examination

Ruler graduated in centimetres and millimetres, protractor, compasses, pen, HB pencil, eraser.
Tracing paper may be used.

Items included with question papers

Nil

Instructions to Candidates

In the boxes above, write your centre number, candidate number, your surname, initials and signature.
Check that you have the correct question paper.
Answer ALL the questions. Write your answers in the spaces provided in this question paper.
You must NOT write on the formulae page.
Anything you write on the formulae page will gain NO credit.
If you need more space to complete your answer to any question, use additional answer sheets.

Information for Candidates

The marks for individual questions and the parts of questions are shown in round brackets: e.g. **(2)**.
There are 27 questions in this question paper. The total mark for this paper is 100.
There are 24 pages in this question paper. Any blank pages are indicated.
Calculators must not be used.

Advice to Candidates

Show all stages in any calculations.
Work steadily through the paper. Do not spend too long on one question.
If you cannot answer a question, leave it and attempt the next one.
Return at the end to those you have left out.

This publication may be reproduced only in accordance with Edexcel Limited copyright policy.
©2010 Edexcel Limited.

Printer's Log. No.
N36761A
W850/R1380/57570 6/6/6/3

N 3 6 7 6 1 A 0 1 2 4

Turn over

edexcel
advancing learning, changing lives

GCSE Mathematics (Linear) 1380

Formulae: Higher Tier

You must not write on this formulae page.
Anything you write on this formulae page will gain NO credit.

Volume of a prism = area of cross section × length

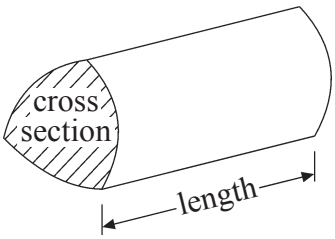

Volume of sphere $= \frac{4}{3}\pi r^3$

Surface area of sphere $= 4\pi r^2$

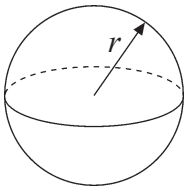

Volume of cone $= \frac{1}{3}\pi r^2 h$

Curved surface area of cone $= \pi r l$

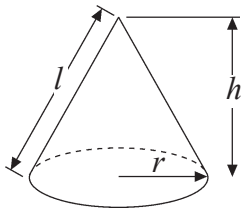

In any triangle ABC

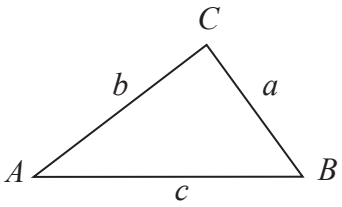

Sine Rule $\frac{a}{\sin A} = \frac{b}{\sin B} = \frac{c}{\sin C}$

Cosine Rule $a^2 = b^2 + c^2 - 2bc \cos A$

Area of triangle $= \frac{1}{2} ab \sin C$

The Quadratic Equation

The solutions of $ax^2 + bx + c = 0$ where $a \neq 0$, are given by

$$x = \frac{-b \pm \sqrt{(b^2 - 4ac)}}{2a}$$

N 3 6 7 6 1 A 0 2 2 4

Leave blank

Answer ALL TWENTY SEVEN questions.

Write your answers in the spaces provided.

You must write down all stages in your working.

You must NOT use a calculator.

1. Simplify $6x + 9y + 2x - 3y$

.....

(Total 2 marks)

Q1

2. Here are the weights, in grams, of 16 eggs.

47	45	50	53	43	61	53	62
58	56	57	47	55	62	58	58

Draw an ordered stem and leaf diagram to show this information.
You must include a key.

Key:

(Total 3 marks)

Q2

Leave blank

3.

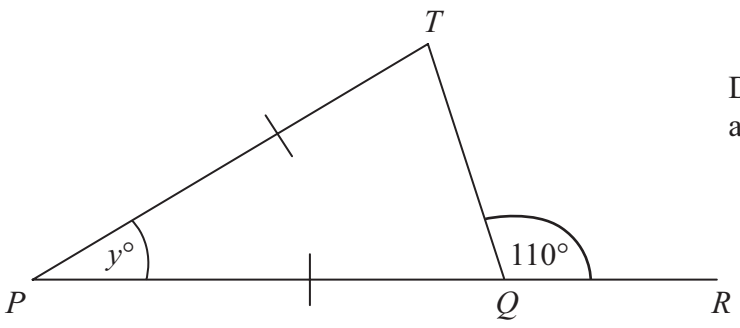

Diagram **NOT** accurately drawn

PQR is a straight line.
PT = *PQ*.

(i) Work out the value of *y*.

.....

(ii) Give reasons for your answer.

.....

.....

.....

Q3

(Total 4 marks)

N 3 6 7 6 1 A 0 4 2 4

Leave blank

4.

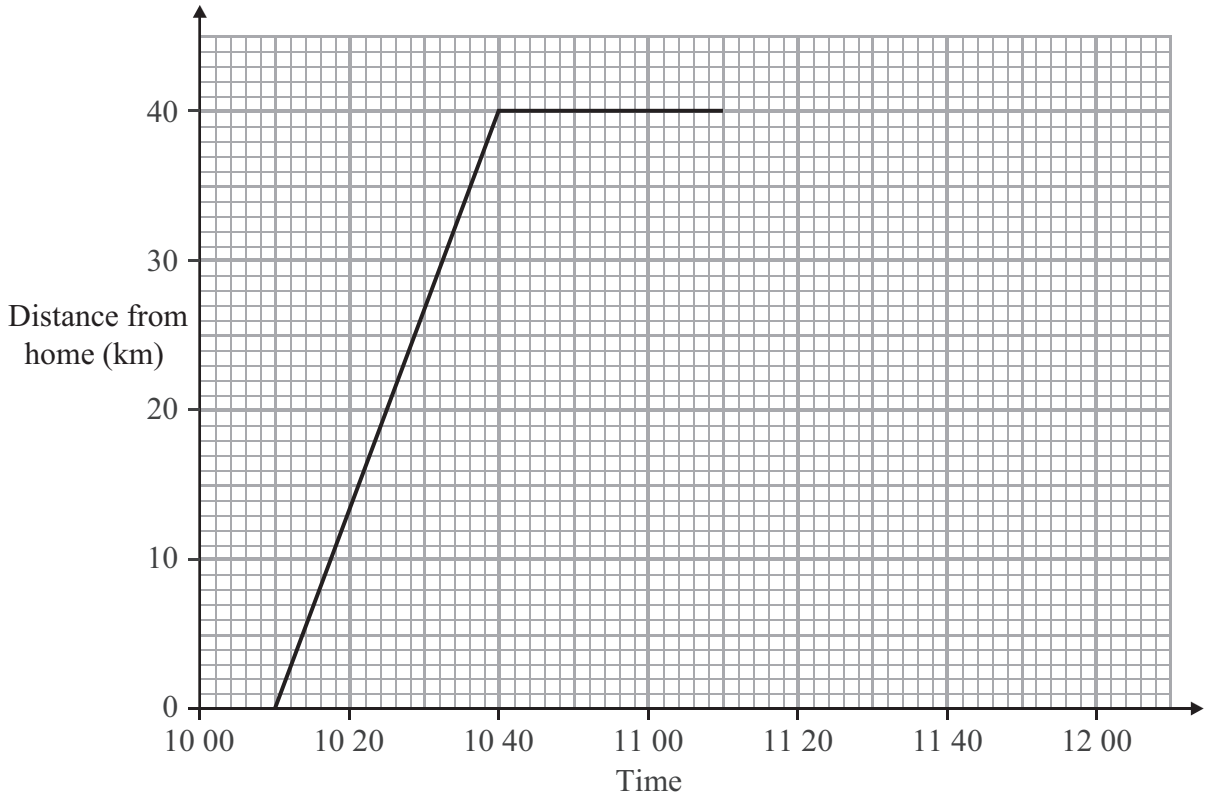

Nigel travelled from his home to his friend's house 40 km away.
He stayed at his friend's house for 30 minutes.
Nigel then travelled home.

Here is part of the distance-time graph for Nigel's journey.

(a) At what time did Nigel leave home?

.....
(1)

(b) How far was Nigel from home at 10 20?

..... km
(1)

Nigel arrived home at 11 50

(c) Complete the distance-time graph.

(1)

(Total 3 marks)

Q4

N 3 6 7 6 1 A 0 5 2 4

Turn over

Leave blank

5.

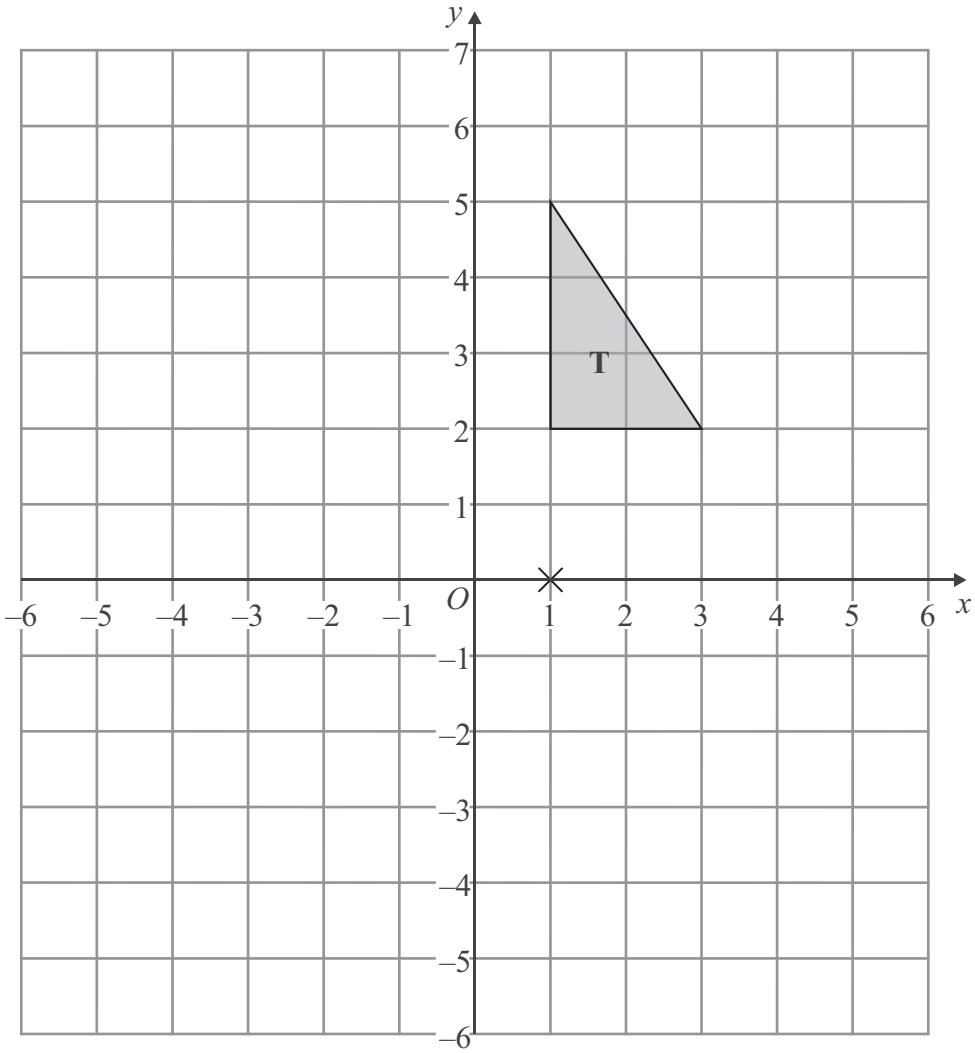

Triangle **T** has been drawn on the grid.

Rotate triangle **T** 180° about the point (1, 0).
Label the new triangle **A**.

Q5

(Total 2 marks)

N 3 6 7 6 1 A 0 6 2 4

Leave blank

6.

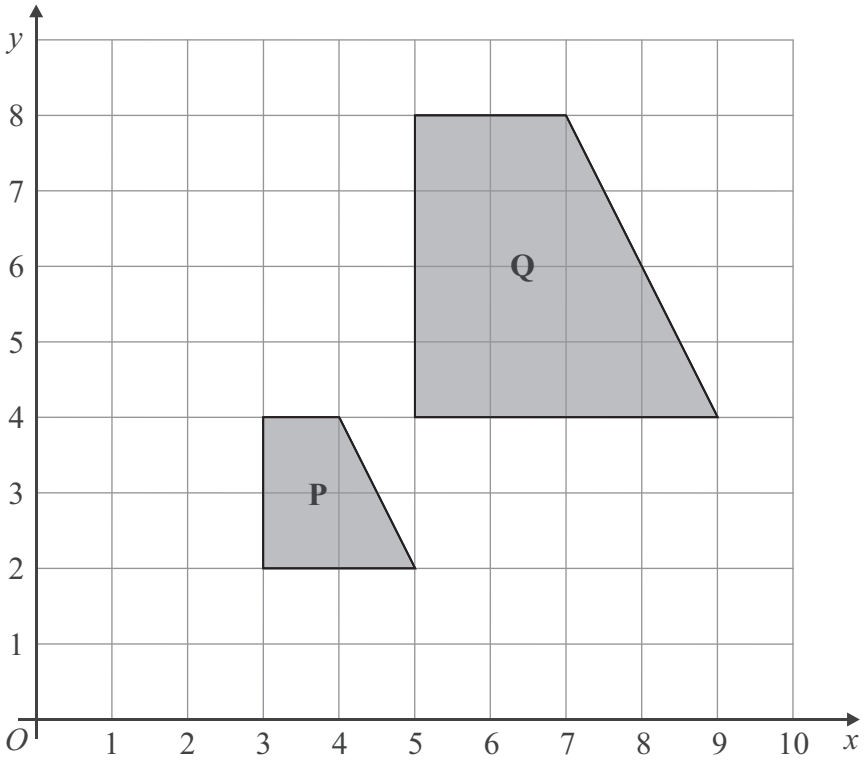

Describe fully the single transformation which maps shape **P** onto shape **Q**.

.....

.....

(Total 3 marks)

Q6

7. Anna and Bill share £40 in the ratio 2 : 3

Work out how much each person gets.

Anna £.....

Bill £.....

(Total 3 marks)

Q7

N 3 6 7 6 1 A 0 7 2 4

Turn over

Leave blank

8. Sasha carried out a survey of 60 students.
She asked them how many CDs they each have.

This table shows information about the numbers of CDs these students have.

Number of CDs	0 – 4	5 – 9	10 – 14	15 – 19	20 – 24
Frequency	8	11	9	14	18

(a) Write down the class interval containing the median.

.....
(1)

(b)

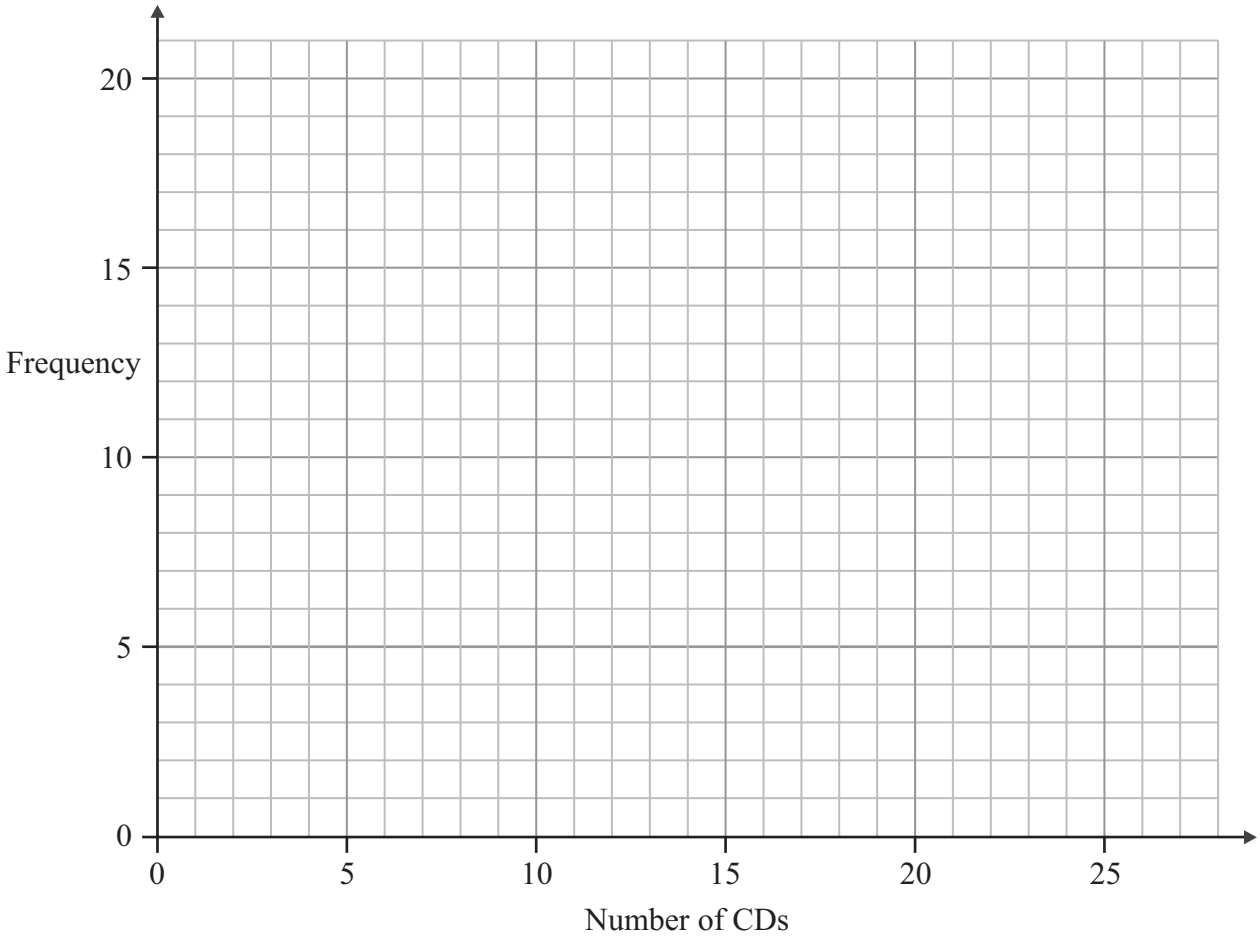

On the grid, draw a frequency polygon to show the information given in the table.

(2) **Q8**

(Total 3 marks)

N 3 6 7 6 1 A 0 8 2 4

Leave blank

9.

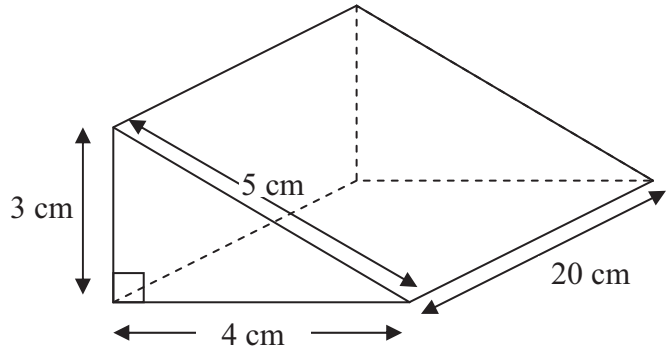

Diagram **NOT** accurately drawn

Work out the volume of the triangular prism.

..... cm^3

(Total 2 marks)

Q9

10. Work out 4.52×36

.....

(Total 3 marks)

Q10

N 3 6 7 6 1 A 0 9 2 4

Turn over

Leave blank

11. There are 300 people in the cinema.

$\frac{1}{6}$ of the 300 people are boys.

$\frac{3}{10}$ of the 300 people are girls.

The rest of the people are adults.

Work out how many people are adults.

..... **Q11**

(Total 4 marks)

12.

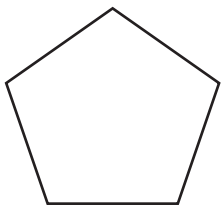

Diagram **NOT** accurately drawn

Work out the size of an exterior angle of a regular pentagon.

..... ° **Q12**

(Total 2 marks)

N 3 6 7 6 1 A 0 1 0 2 4

Leave blank

13. Anil wants to find out how many DVDs people buy.

He uses this question on a questionnaire.

How many DVDs do you buy?

☐ 1 – 5 ☐ 5 – 10 ☐ 10 – 15 ☐ 15 – 20

Write down **two** different things wrong with this question.

1 .....

.....

2 .....

.....

Q13

(Total 2 marks)

Leave blank

14. (a) Complete the table of values for $y = x^2 + x - 3$

x	–4	–3	–2	–1	0	1	2
y	9		–1	–3			3

(2)

(b) On the grid below, draw the graph of $y = x^2 + x - 3$ for values of x from –4 to 2

(2)

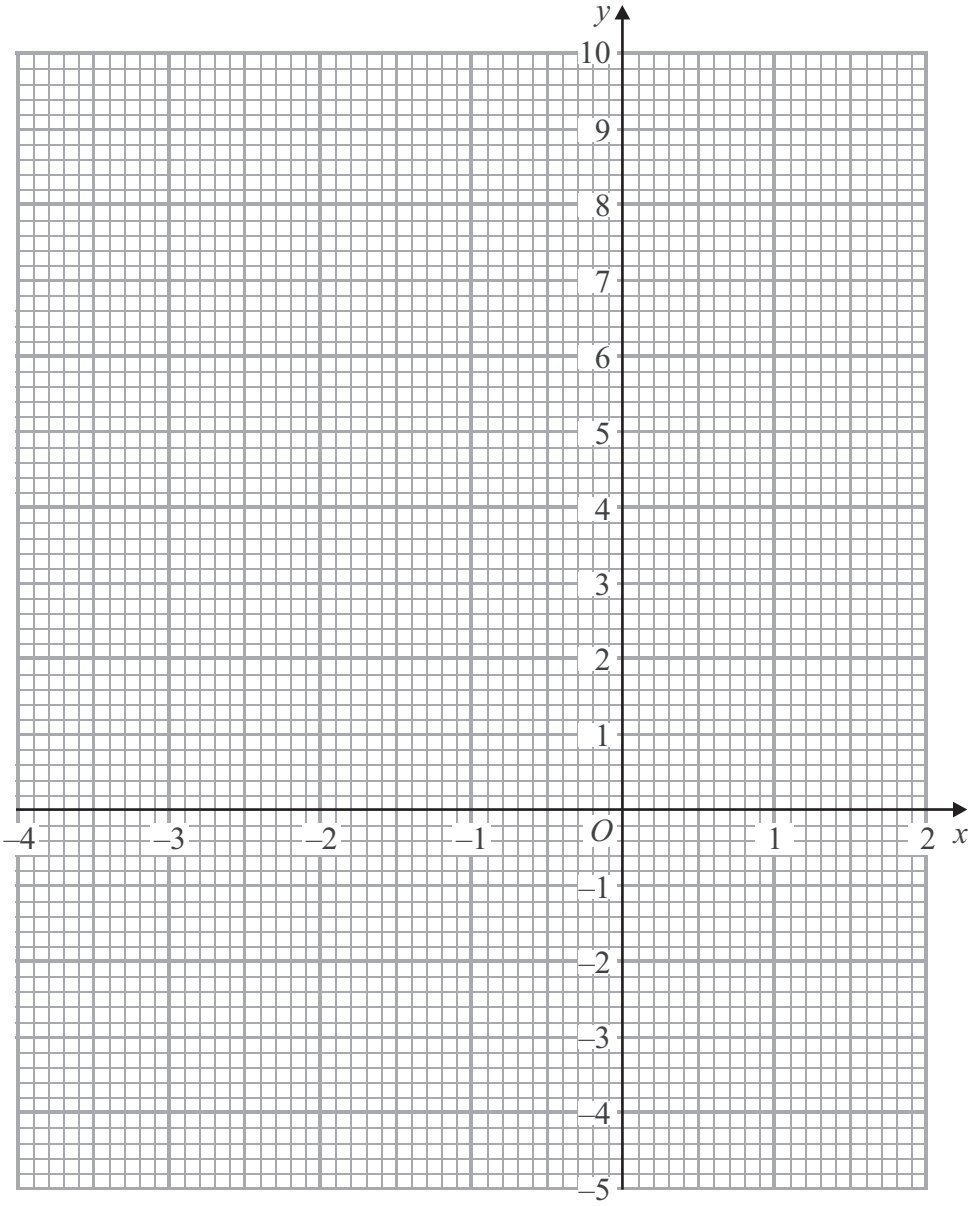

N 3 6 7 6 1 A 0 1 2 2 4

Leave blank

(c) Use your graph to find estimates for the solutions of $x^2 + x - 3 = 0$

$x =$ .....

$x =$ .....

(1)

(Total 5 marks)

Q14

15. Express 180 as a product of its prime factors.

.....

(Total 3 marks)

Q15

16. Work out $3\frac{1}{4} \times 2\frac{2}{3}$

Give your answer in its simplest form.

.....

(Total 3 marks)

Q16

Leave blank

17. (a) Factorise $3x + 12$

.....
(1)

(b) Solve $4(2x - 3) = 5x + 7$

$x =$ .....
(3)

(c) Expand and simplify $(y + 4)(y + 5)$

.....
(2)

(d) Factorise fully $8x^2 + 12xy$

.....
(2)

Q17

(Total 8 marks)

N 3 6 7 6 1 A 0 1 4 2 4

Leave blank

18.

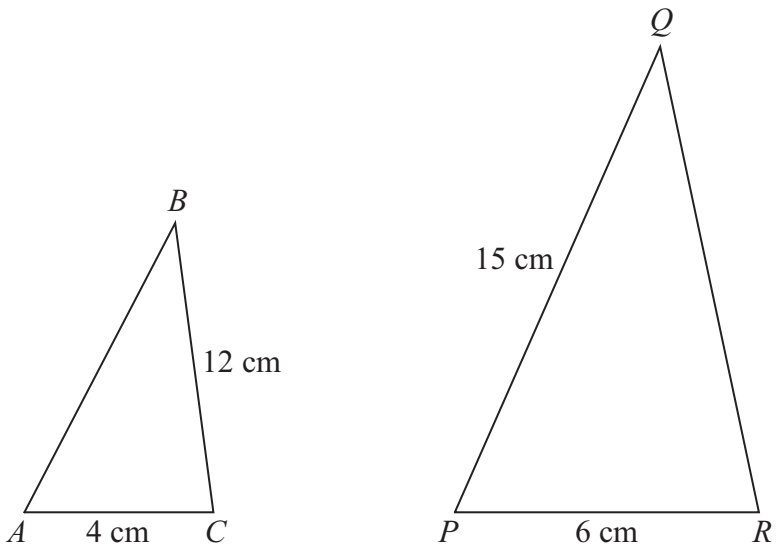

Diagrams **NOT** accurately drawn

Triangles *ABC* and *PQR* are mathematically similar.

Angle *A* = angle *P*.
Angle *B* = angle *Q*.
Angle *C* = angle *R*.
AC = 4 cm.
BC = 12 cm.
PR = 6 cm.
PQ = 15 cm.

(a) Work out the length of *QR*.

.....cm
(2)

(b) Work out the length of *AB*.

.....cm
(2)

Q18

(Total 4 marks)

N 3 6 7 6 1 A 0 1 5 2 4

Turn over

Leave blank

19. Arwen buys a car for £4000
The value of the car depreciates by 10% each year.

Work out the value of the car after two years.

£ .....

Q19

(Total 3 marks)

20. (a) Here are some expressions.

a^3b	$a^2(c + b)$	$4abc$	$ab + c^3$	$4\pi c^2$

The letters a, b, and c represent lengths.
π and 4 are numbers that have no dimension.

Two of the expressions could represent volumes.
Tick the boxes (✓) underneath these two expressions.

(2)

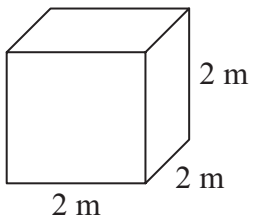

Diagram **NOT** accurately drawn

The volume of this cube is 8 m^3.

(b) Change 8 m^3 into cm^3.

..... cm^3

(2)

Q20

(Total 4 marks)

N 3 6 7 6 1 A 0 1 6 2 4

Leave blank

21. Solve the simultaneous equations

$$3x + 2y = 8$$
$$2x + 5y = -2$$

$x =$ .....

$y =$ .....

(Total 4 marks)

Q21

Leave blank

22. The table gives some information about the delays, in minutes, of 80 flights.

Delay (n minutes)	**Frequency**
$0 < n \leqslant 20$	16
$20 < n \leqslant 30$	26
$30 < n \leqslant 40$	23
$40 < n \leqslant 50$	10
$50 < n \leqslant 60$	5

(a) Write down the modal class interval.

.....

(1)

(b) Complete the cumulative frequency table.

Delay (n minutes)	**Cumulative Frequency**
$0 < n \leqslant 20$	
$0 < n \leqslant 30$	
$0 < n \leqslant 40$	
$0 < n \leqslant 50$	
$0 < n \leqslant 60$	

(1)

(c)

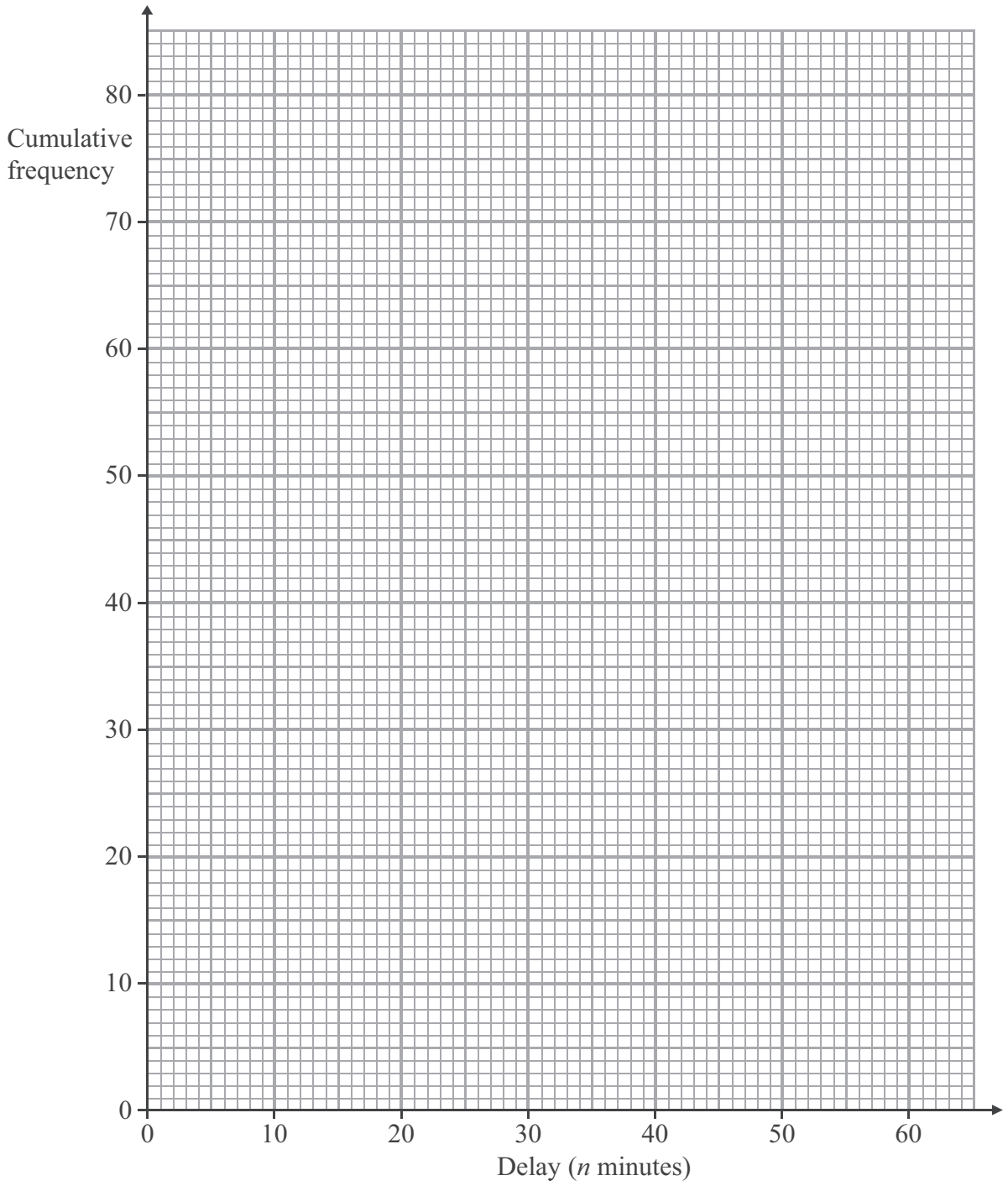

On the grid opposite, draw a cumulative frequency graph for your table.

(2)

(d) Use your graph to find an estimate for

(i) the median delay,

..... minutes

(ii) the interquartile range of the delays.

..... minutes

(3)

N 3 6 7 6 1 A 0 1 8 2 4

Leave blank

Q22

(Total 7 marks)

N 3 6 7 6 1 A 0 1 9 2 4

Turn over

Leave blank

23.

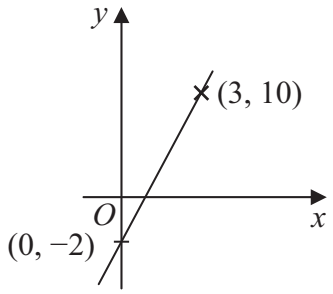

Diagram **NOT** accurately drawn

A straight line passes through (0, –2) and (3, 10).

Find the equation of the straight line.

.....

Q23

(Total 3 marks)

24. Find the value of

(i) 6^0

.....

(ii) $64^{\frac{1}{2}}$

.....

(iii) $\left(\frac{27}{8}\right)^{-\frac{2}{3}}$

.....

Q24

(Total 4 marks)

N 3 6 7 6 1 A 0 2 0 2 4

Leave blank

25.

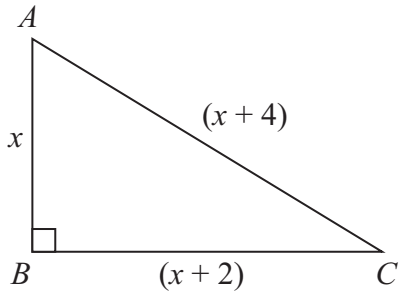

Diagram **NOT** accurately drawn

ABC is a right-angled triangle.
All the measurements are in centimetres.

$AB = x$
$BC = (x + 2)$
$AC = (x + 4)$

(a) Show that $x^2 - 4x - 12 = 0$

(3)

(b) (i) Solve $x^2 - 4x - 12 = 0$

.....

(ii) Hence, write down the length of *AC*.

AC = ... cm

(4)

(Total 7 marks)

Q25

N 3 6 7 6 1 A 0 2 1 2 4

Turn over

Leave blank

26. There are 3 orange sweets, 2 red sweets and 5 yellow sweets in a bag.

Sarah takes a sweet at random.
She eats the sweet.
She then takes another sweet at random.

Work out the probability that both the sweets are the same colour.

.....

Q26

(Total 4 marks)

N 3 6 7 6 1 A 0 2 2 2 4

Leave blank

27.

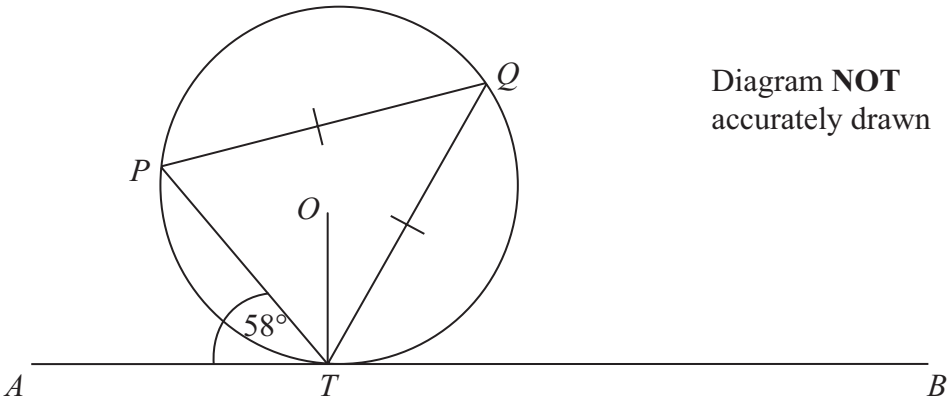

Diagram **NOT** accurately drawn

P, *Q* and *T* are points on the circumference of a circle, centre *O*.
The line *ATB* is the tangent at *T* to the circle.

PQ = *TQ*.
Angle *ATP* = 58°.

Calculate the size of angle *OTQ*.
Give a reason for each stage in your working.

..... °

Q27

(Total 5 marks)

TOTAL FOR PAPER: 100 MARKS

END

N 3 6 7 6 1 A 0 2 3 2 4

BLANK PAGE